Framework for Learning from Home – Year 1 Week 5

You will need help from a parent/carer. Show each completed activity to your parents so they can check it and/or help you post it on Seesaw.

	Monday 9th August 2021	Tuesday 10th August 2021	Wednesday 11th August 2021	Thursday 12th August 2021	Friday 13th August 2021
Task	Take lots of breaks today!	Take lots of breaks today!	Take lots of breaks today!	Take lots of breaks today!	Take lots of breaks today!
Session 1	**English** **<u>Sound Waves</u>** Go to <u>Unit 23</u> on <u>www.soundwaveskids.com.au</u> This week's sound is "ir, ur, or, er". Click on the *Sound Info Kit.* Listen to the chant and do the actions. Click on *List Words*, read your "ir, ur, or, er" words and write them on a piece of paper. Explore the sound further by clicking on the *Segmenting Tool*. Use this tool to work out how many sounds are in each word. **<u>Reading</u>** Choose a Picture book or a levelled book to read aloud from <u>www.in2era.com.au</u> or from your home with a	**English** **<u>Sound Waves</u>** Practise your "ir, ur, or, er" List Words by writing a sentence for 8 of your words using adjectives, verbs and adverbs. Explore the sound and play the *Grapheme Sort* game on <u>www.soundwaveskids.com.au</u> **<u>Reading</u>** Choose a Picture book or a levelled book to read aloud from <u>www.in2era.com.au</u> or from your home with a parent/carer. Before reading the book, talk about what you think is going to happen by looking at the pictures.	**English** **<u>Reading</u>** Listen to Mr Philpott read *The Pigeon Has To Go To School* by Mo Willems on Seesaw. After reading the story, retell what happened at the beginning, middle and end. (If you do not have a device, choose a book to read aloud with a parent/carer.) **<u>Writing</u>** Yesterday you learnt about persuasive writing and what an opinion and reason is. Now that you have read The Pigeon Has To Go To School, think of two or three reasons why the pigeon SHOULD go to school and write your opinion and reasons in three or four	**English** **<u>Sound Waves</u>** Complete the "ir, ur, or, er" Student Activity page (page 50) by going to the Sound Waves website and clicking 'Student Activity Pages' or using the tools on Seesaw or filling it in below. 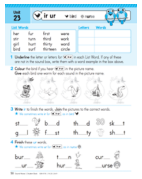 Explore the sound and play the *Unjumbler* game on <u>www.soundwaveskids.com.au</u> **<u>Reading</u>** Listen to Mr Philpott read *The Pigeon Has To Go To School* by Mo Willems on Seesaw. (If you do not have	**English** **<u>Sound Waves</u>** Complete the "ir, ur, or, er" Student Activity page (page 51) by going to the Sound Waves website and clicking 'Student Activity Pages' or using the tools on Seesaw or filling it in below. 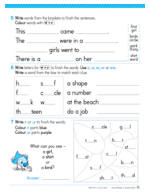 Explore the sound and play the *Grapheme Trek* game on <u>www.soundwaveskids.com.au</u> **<u>Reading</u>** Choose a Picture book or a levelled book to read aloud from <u>www.in2era.com.au</u> or

	Monday 9th August 2021	Tuesday 10th August 2021	Wednesday 11th August 2021	Thursday 12th August 2021	Friday 13th August 2021
	parent/carer and answer these questions. • What was this book about? Who was your favourite character and why? **<u>Writing: Mrs Papadoplous' Writing Lesson</u>** Have a look at the Powerpoint Presentation on Facts and Opinions. You can complete the attached worksheet OR draw a line in the middle of your page, with the title that says Fact on the left side and Opinion on the right side. You need to decide whether the sentences on the Powerpoint are facts or opinions and sort them into the table. Fact or Opinion Fact | Opinion	**<u>Writing: Mrs Papadoplous' Writing Lesson</u>** Have a look at the PowerPoint Presentation on Persuasive Writing. After viewing the presentation, you will need to decide whether Summer is better than Winter. Once you have your opinion, you will be writing a text to persuade your teacher. You can complete your persuasive writing on the worksheet OR in a workbook with an Opinion heading and a Reasons heading. Persuasive Writing Is Summer better than Winter? Opinion: Reasons:	persuasive sentences. Your first sentence will be your opinion. Your second, third and fourth sentences will be your reasons. Don't forget your opinion and reason sentence starters that you learnt yesterday. For example: I strongly believe the pigeon should go to school. Firstly, _____ Secondly, _____ Thirdly, _____ (If you read another book, think of reasons why YOU should go to school) **<u>Library</u>** We will have a zoom session with Mr Philpott (See the Seesaw Activity for more details) **10:30am-11am:** 1D, 1P, 1T **11:30am-12pm:** 1C, 1K, 1L, 1W	a device, choose a book to read aloud with a parent/carer.) **<u>Writing</u>** Now that you have read The Pigeon Has To Go To School again, think of two or three reasons why the pigeon SHOULD NOT go to school and write your opinion and reasons in three or four persuasive sentences. Your first sentence will be your opinion. Your second, third and fourth sentences will be your reasons. Use different sentence starters today. For example: In my opinion the pigeon should not go to school. Firstly, _____ Another reason is, _____ Most importantly, _____ (If you read another book, think of reasons why YOU should not go to school)	from your home with a parent/carer. **<u>Writing</u>** In Winter, are jumpers better than jackets? Choose which you think is better and explain why in at least three to four sentences. You need to persuade me with a strong opinion (first sentence) and even stronger reasons (next three to four sentences) as to why you have chosen jackets or jumpers. Remember these need to be your BEST reasons. For example: I strongly believe that _____ are better than _____. To begin with, _____. Secondly, _____. Last but not least, _____.

© NSW Department of Education, Aug-21

	Monday 9th August 2021	Tuesday 10th August 2021	Wednesday 11th August 2021	Thursday 12th August 2021	Friday 13th August 2021
Break	Break (30mins) Eat and Play	Break (30mins) Eat and Play	Break (30mins) Eat and Play	Break (30mins) Eat and Play	Break (30mins) Eat and Play
Session 2	**Mathematics: <u>Whole Number</u>** We can show numbers in lots of different ways! Play the game 'Numbers up to 50' on https://au.splashlearn.com/place-value-games-for-year-1 You will now practise how to represent numbers in different ways on the worksheet. 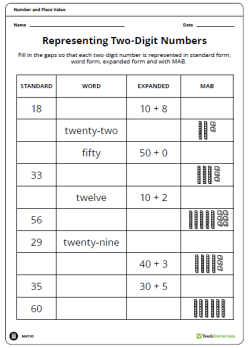 Extension: choose four different three-digit numbers and show how you would represent them in standard, word, expanded and blocks (MAB).	**Mathematics: <u>Division</u>** Division means sharing! 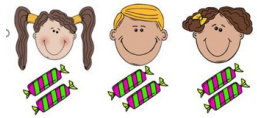 Watch the video: https://www.youtube.com/watch?v=0b4beyJ4oG4&list=PLBKqAzM4hQF43-tY2LyD197dgfqKOq-an You will be sharing objects equally between 2 groups. For example: Share 10 lollies equally between 2 people. 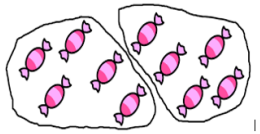 Each person will get 5 lollies each. I have shared the lollies equally. Show how you would share these into 2 equally sized groups using the objects: 1. Share 8 socks equally between 2 dads. How many	**Mathematics: <u>Division</u>** Division is the same as sharing! Watch the video: https://www.youtube.com/watch?v=fgoUVDoHx5M You will be sharing objects equally between a number of groups. For example: Share 9 oranges equally between 3 monsters. 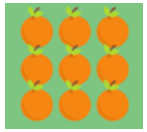 Each monster will get 3 oranges. 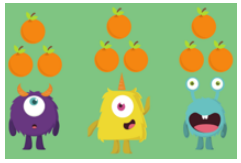 Draw the following and write the answer to each question: 1. Share 6 carrots equally between 3 rabbits. How many carrots will each rabbit get?	**Mathematics: <u>Length</u>** Choose 3 items around your home. For example, a pencil, rubber, ruler, spoon or fork. Complete these sentences: The _____ is **longer** than the _____. The _____ is **shorter** than the _____. The _____ is the shortest of all 3 items. The _____ is the longest of all 3 items.	**Mathematics: <u>Length</u>** Measure the length of your bed. 1. Before you measure, estimate how many steps you think it will take to get from one end to the other. 2. Put one foot in front of the other, make sure there are no gaps or overlaps and count how many steps to get from one end to the other. Measure the length of your desk or a table. 1. Before you measure, estimate how many hand-spans you think it will take to get from one end to the other. 2. Place your hand on one end of the desk and measure how many hand-spans it will take to get from one end to the other.

	Monday 9th August 2021	Tuesday 10th August 2021	Wednesday 11th August 2021	Thursday 12th August 2021	Friday 13th August 2021
	PDHPE Exploring skipping • Keep your feet low • Spring up to gain height • Use different arm positions • Move in a step, hop motion Practise skipping around your home as best as you can. Explain to an adult which of the different arm positions were most effective when skipping.	socks will each dad get? 2. Share 12 pencils equally between 2 girls. How many pencils will each girl get? 3. Share 16 blocks equally between 2 children. How many blocks will each child get? Take a photo of your equal groups. Don't forget to count how many each person got (for each question)! Optional: Play some games on www.imathskids.com.au Password: down064 **PDHPE** Watch a Cosmic Kids Yoga video and follow the fun movements on www.youtube.com/user/CosmicKidsYoga or make up your own Yoga moves listening to music.	2. Share 15 bananas equally between 5 gorillas. How many bananas will each gorilla get? 3. Share 12 cupcakes equally between 4 boys. How many cupcakes will each boy get? Extension: Make up your own division number story. **WELLBEING WEDNESDAY!** **12:00pm to 3:00pm** Try these activities with your family today. • Go for a walk with a family member • Do something for a family member – you could help make lunch, tidy part of the house or fold the washing	**PDHPE** **Dribbling** Explore different ways of dribbling a ball • along a line • around a family member • around markers Set up an 'obstacle course' with markers as 'gates'. These markers could be any furniture you have at home. You have to dribble a ball along and around the markers, if you lose control and miss the gate, you have to regain control and go through the gate. If you don't have a ball that bounces, still complete an obstacle course at home but make it really tricky!	**PDHPE** Design a healthy menu for a day at home. Present your menu in a creative way. 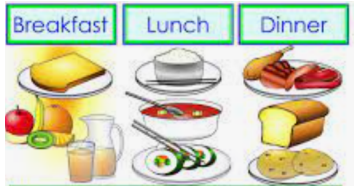

© NSW Department of Education, Aug-21

	Monday 9th August 2021	Tuesday 10th August 2021	Wednesday 11th August 2021	Thursday 12th August 2021	Friday 13th August 2021
Break	Break (1 hour) Eat and Play	Break (1 hour) Eat and Play	Break (1 hour) Eat and Play	Break (1 hour) Eat and Play	Break (1 hour) Eat and Play
Session 3	**Community Language** Complete an activity from the Community Language framework on Seesaw.	**Science & Technology** **<u>Earth and Space</u>** Look at the two pictures. One photo is of the night sky in the city and the other photo is the night sky in the country. The city has lots of buildings and the country has lots of grasslands. What do you think is the same and what is different about the two pictures? Why do you think the pictures are different if they are looking at the same sky? Use the Venn Diagram template to record your noticings. 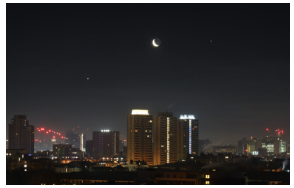 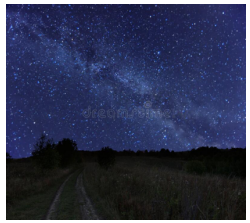	**WELLBEING WEDNESDAY!** **12:00pm to 3:00pm** • Learn a new skill such as origami or juggling (you can use objects such as rolled up socks) • https://www.youtube.com/watch?v=KfnyopxdJXQ	**Geography** **<u>Weather and Seasons</u>** Today we will be learning about the way the weather and seasons change areas where we live. Can you think of some weather changes that have occurred in Australia that have caused changes in where we live? Here is one of them: Watch BTN 'Drought Explained' https://www.abc.net.au/btn/classroom/drought-explained/10488726 Answer the questions: What is a drought? What happens to farms during a drought? Draw and label a picture of what you think a farm would look like during a drought.	**Creative Arts** **<u>Visual Arts</u>** Create an artwork of the night sky. Use any materials you have at home and be as creative as you can! You might like to imagine the night sky out your window or choose a place of your choice. Here are some examples: 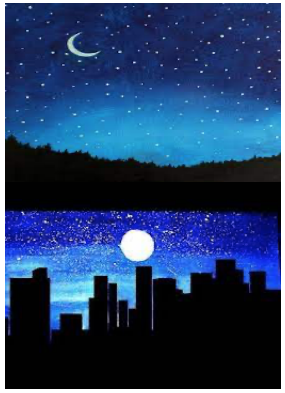 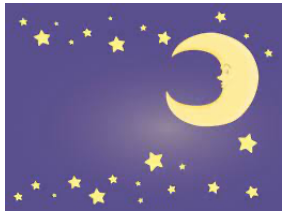

“ir, ur, or, er” List Words		“ir, ur, or, er” Extension List Words	
BLM WL22 ir ur		birthday	learn
her	first	burnt	nurse
stir	third	certain	purple
girl	thirty	circus	purse
bird	thirteen	early	Thursday
fur	were	earth	turned
turn	work	furniture	weren’t
hurt	word	heard	world
surf	circle		

© NSW Department of Education, Aug-21

Power Point Presentation for the Monday Writing Lesson about Facts and Opinions (Begin at the Number 1 slide)

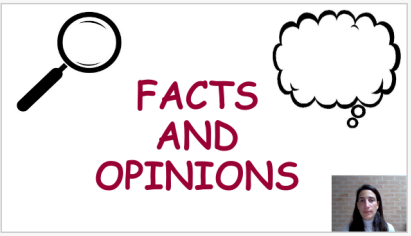

1 0:08

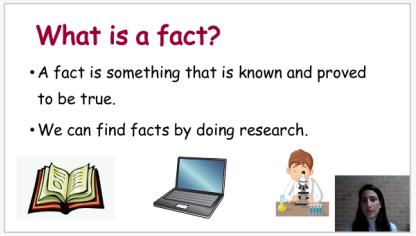

2 0:20

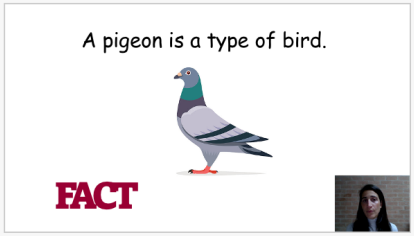

3 0:09

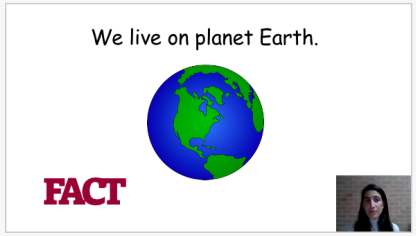

4 0:08

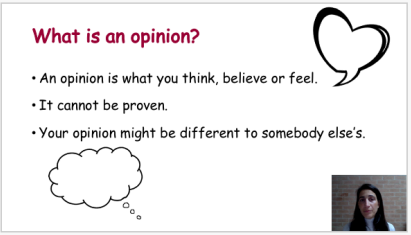

5 0:21

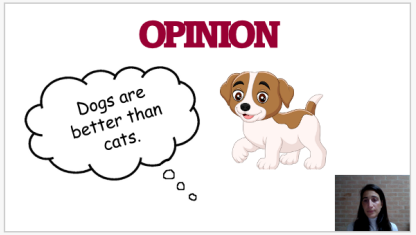

6 0:16

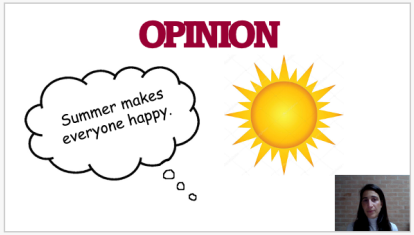

7 0:13

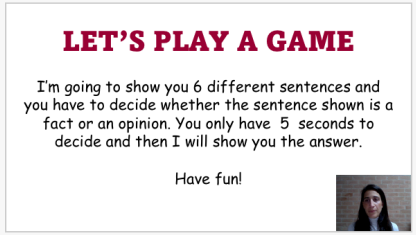

8 0:18

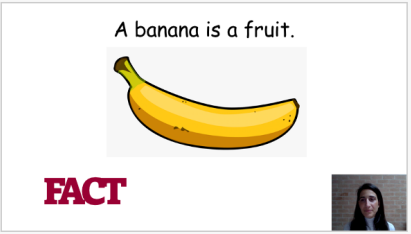

9 0:12

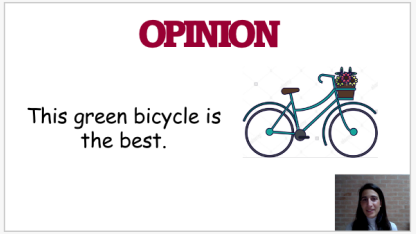

10 0:14

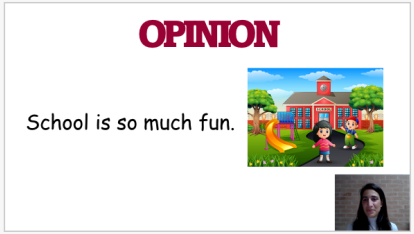

11 0:10

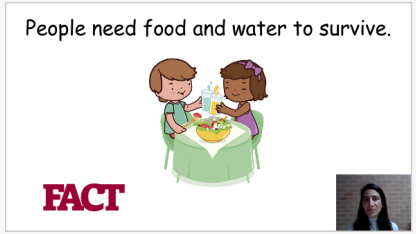

12 0:15

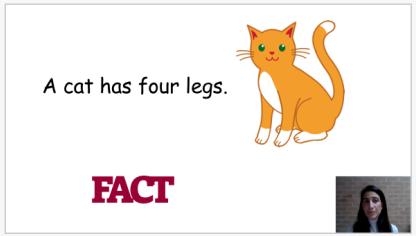

13 0:10

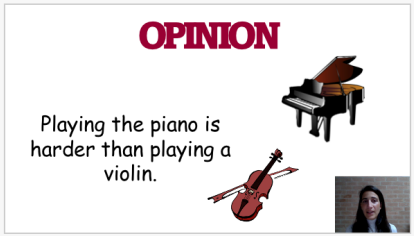

14 0:19

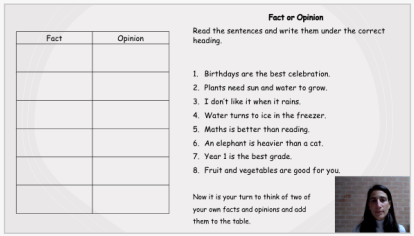

15 1:36

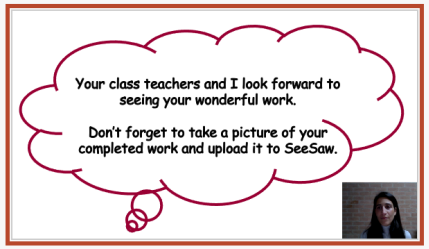

16 0:15

Fact or Opinion

Fact	Opinion

Number and Place Value

Name _____ Date _____

Representing Two-Digit Numbers

Fill in the gaps so that each two-digit number is represented in standard form, word form, expanded form and with MAB.

STANDARD	WORD	EXPANDED	MAB
18		10 + 8	
	twenty-two		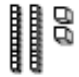
	fifty	50 + 0	
33			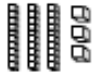
	twelve	10 + 2	
56			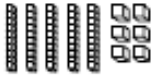
29	twenty-nine		
		40 + 3	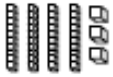
35		30 + 5	
60			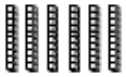

MATHS TeachStarter.com

Power Point Presentation for the Tuesday Writing Lesson about Persuasive Writing (Begin at the Number 1 slide)

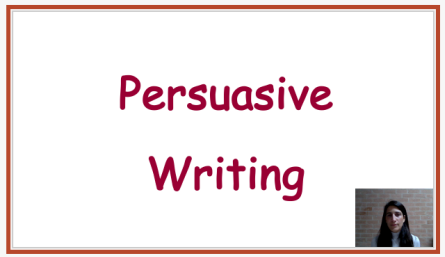

1 0:08

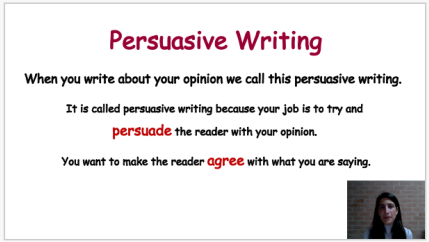

2 0:22

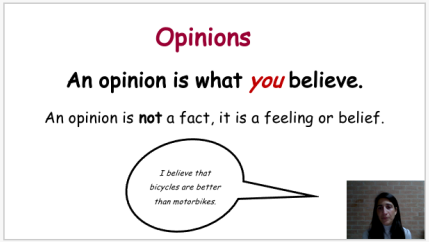

3 0:20

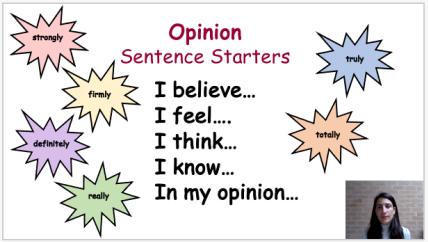

4 0:57

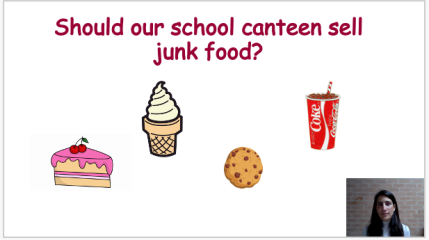

5 0:12

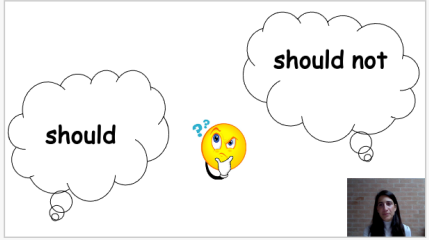

6 0:16

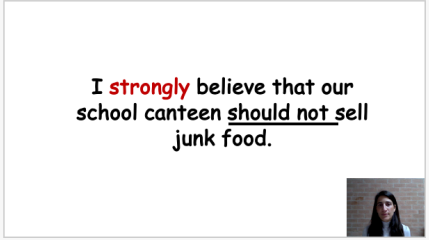

7 0:17

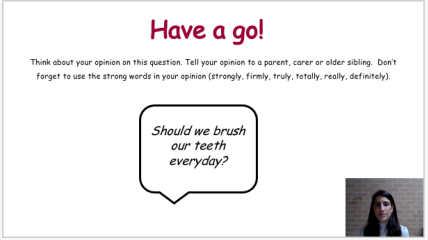

8 1:11

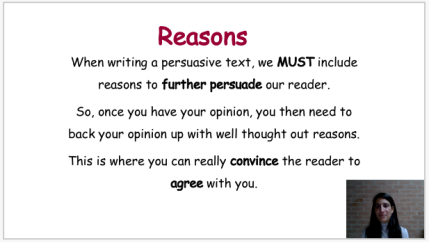

9 0:23

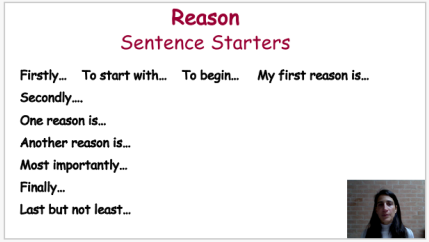

10 0:47

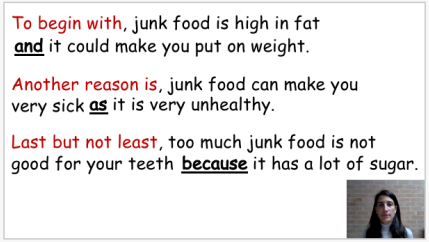

11 1:52

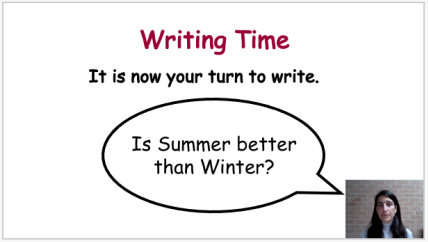

12 0:11

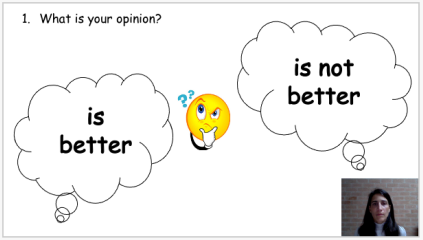

13 0:17

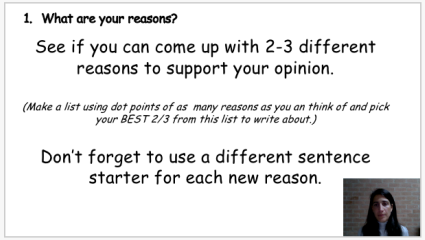

14 0:43

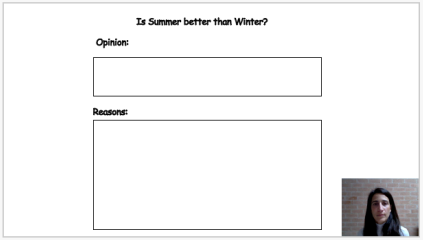

15 0:18

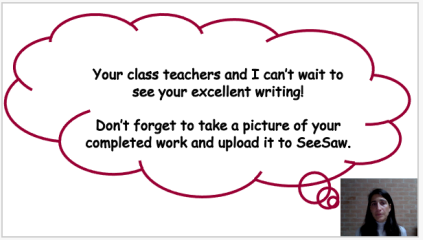

16 0:29

Persuasive Writing

Is Summer better than Winter?

Opinion:

Reasons:

© NSW Department of Education, Aug-21

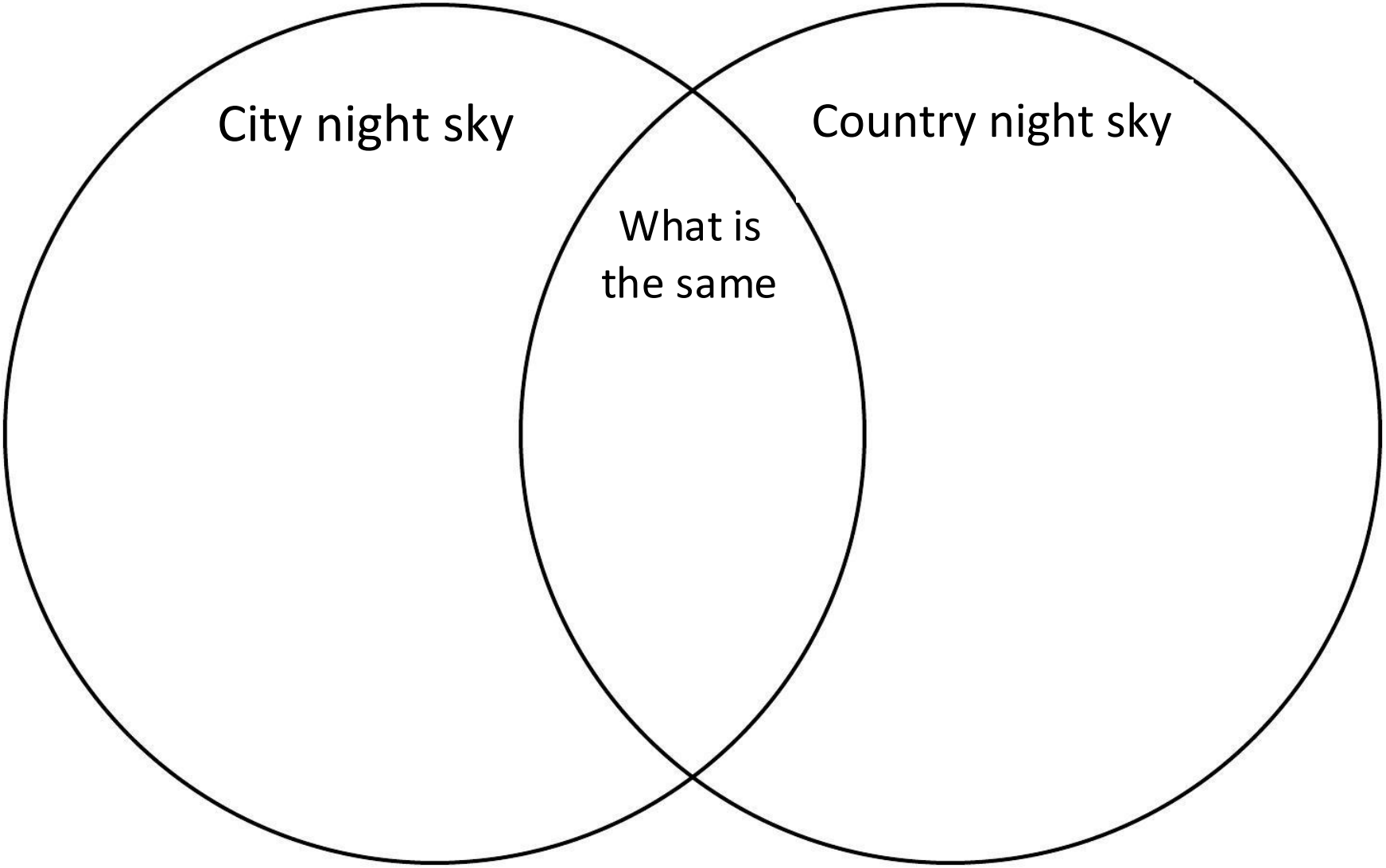
City night sky
Country night sky
What is the same

Unit 23

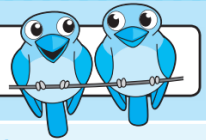

ir ur bird nurse

List Words

her	fur	first	were
stir	turn	third	work
girl	hurt	thirty	word
bird	surf	thirteen	circle

Letters	Words

1 **Underline** the letter or letters for ir ur in each List Word. If any of these are not in the sound box, write them with a word example in the box above.

2

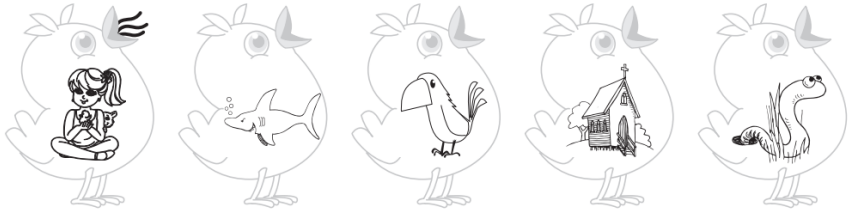

Colour the bird if you hear ir ur in the picture name.
Give each bird one worm for each sound in the picture name.

3 **Write** ir to finish the words. **Join** the pictures to the correct words.
★ We sometimes write ir for ir ur, as in bird.

st___ 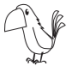 b___d th___d 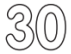 sk___t

g___l 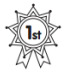 f___st th___ty 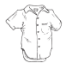 sh___t

4 **Finish** these ur words.
★ We sometimes write ur for ir ur, as in nurse.

bur___ 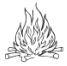 t___n 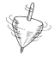 cur___ 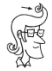

___ur___ 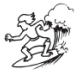 hur___ 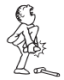 ___urse 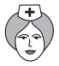

 ISBN 978 1 74135 156 9

5 **Write** words from the brackets to finish the sentences.
Colour words with ir ur.

This _____ came _____. [first girl]

The _____ were in a _____. [birds circle]

_____ girls went to _____. [work Thirty]

There is a _____ on her _____. [shirt word]

6 **Write** letters for ir ur to finish the words. **Use** ir, ur, er, or or ere.
Write a word from the box to match each clue.

h___	s___f	a shape	_____
f___	c___cle	a number	_____
w___k	w___	at the beach	_____
th___teen		do a job	_____

7 **Write** ir or ur to finish the words.
Colour ir parts **blue**.
Colour ur parts **purple**.

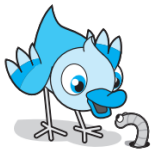

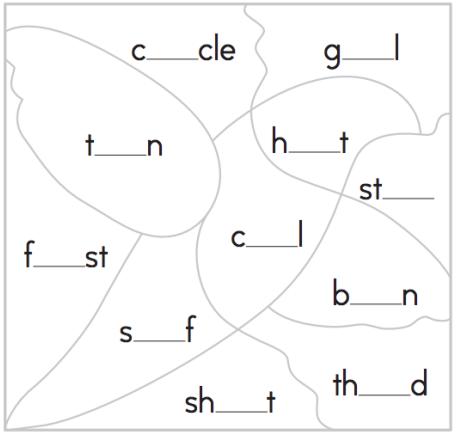

What can you see –
a girl,
a shirt
or
a bird?

Answer: _____

ISBN 978 1 74135 156 9

© NSW Department of Education, Aug-21