Framework for Learning from Home – Year 5 2021 Week 3

Education Week 26th – 30th Theme: Lifelong Learners

For some of the below activities you may need your parents help. Show each completed activity to your parents to check.

	Monday 26h July	Tuesday 27th July	Wednesday 28th July	Thursday 29th July	Friday 30th July
Morning	**English** **Education Week!** This week is Education Week and the theme for this year is 'Lifelong Learners'. For your first Education Week task, you will need to create a large sign that says what 'lifelong learning' means to you. Hold up your sign and get someone to take a photo of you. Make sure the writing on your sign is clearly visible in your photo. Upload it to Teams. Have a look at Miss Patmore's example: 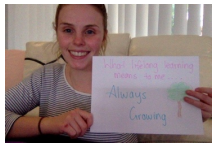	**English** **Education Week!** This week is Education Week and the theme for this year is 'Lifelong Learners'. Please complete the activity below where you will have to interview a parent or grandparent about what their experience in 'learning' is. Create an iMovie during the week with your interview and compare your learning experience to theirs. **Reading:** Read one	**English** **Reading:** Read or listen to the news article of the day from https://www.kidsnews.com.au/ and complete the quick quiz related to it. Copy and paste the questions into your PowerPoint and complete them. **Spelling:** complete a task from the spelling grid using this week's soundwaves word list. **Writing:** Using this story starter for 'The Great Scam', continue the story. Remember to use your 7 Steps for Writing	**English** **Reading and Responding:** Read one chapter of a novel or text from your school magazine. https://bit.ly/2UtJxKg Think about how the story you read made you feel. Write and make about a connection: text to text; text to world; or text to self. **Spelling:** complete a task from the spelling grid using this week's soundwaves word list.	**English** **Reading:** Listen to the Squiz Kids daily podcast: https://www.squizkids.com.au/ **Respond:** Record the 5 most interesting facts. Why are they interesting to you? **Journal writing**: write some personal and academic goals you have for yourself for Term 3. **Soundwaves:** Complete one page of Unit 21 below and the online activities for this

	Monday 26h July	Tuesday 27th July	Wednesday 28th July	Thursday 29th July	Friday 30th July
	Viewing: have a look at the stimulus below 'The Great Scam' and write down 5 of your noticings. **Respond**: answer these questions based on the stimulus. 1. What are the girl's plans? 2. What are these 'orders that the text refers to? 3. What is the girl up to? 4. What might it say on her website? 5. Where does she get the dogs from? 6. Do you recognise the breed of dog in the picture? 7. How many do you think she has sold so far and when do you think she will stop? **Spelling**: Complete one page of Unit 21 below and the online activities for this week's unit. www.soundwaveskids.com.au Access code: sit815 **Extension**: Please note, there is an extension word list. Write a paragraph with at least 10 words from this Extension list. Find the	chapter of a novel or text from your school magazine. Write down at least 10 new or unfamiliar words and write their meanings. Write a paragraph that includes all words. https://bit.ly/2UtJxKg **Respond:** using the stimulus from Monday 'The Great Scam' complete the following grammar activities: Collective Nouns Collective nouns are names for a collection or number of things. Can you find the collective noun for the following things? - dalmatians - frogs - ants - owls - camels - lions - people - monkeys - bears **Optional Extension Activity:** Complete the Olympic Games 'Host City' Research Inquiry Task	strategies to make your story engaging. *'So far, her plans had all been successful. The orders kept flooding in on her website, and she had to work tirelessly just to keep up!* Can you continue the story about 'The Great Scam'? Put yourself in the girl's shoes and explain the reason behind creating such a great scam. How long would it be until someone realised what she was up to? Would they ever? What would she do if someone found out they were being scammed? **Education Week Activity:** please work on continuing your Education Week iMovie.	**Writing:** Write an Acrostic Poem about a word of your choice. eg Winter, Sport, July, Mathematics **Optional Extension Activities:** Write a speech about the Olympic Games Host City. Use the Speech Planner template below to guide you. **Education Week Activity:** Please access the following link to take part in a self-directed virtual tour of the art gallery https://www.artgallery.nsw.gov.au/art/channel/	week's unit. www.soundwaveskids.com.au Access code: sit815 **Optional Extension Activity The Great Scam':** Can you design the front page of the girl's website? .

© NSW Department of Education, Jul-21

	Monday 26h July	Tuesday 27th July	Wednesday 28th July	Thursday 29th July	Friday 30th July
	dictionary meaning of at least 10 words.	below.			
Break	Break	Break	Break	Break	Break
Middle	**Mathematics:** <u>Collecting Data - 'ROLL A DICE ACTIVITY'</u> Roll the dice 40 times. Record what number is rolled each time using a table. You can use this online dice spinner if you don't have dice at home. https://nrich.maths.org/6717 <table><tr><th>Roll</th><th>Outcome</th></tr><tr><td>1</td><td></td></tr><tr><td>2</td><td></td></tr><tr><td>3</td><td></td></tr><tr><td>4</td><td></td></tr><tr><td>5</td><td></td></tr></table> Complete the **HotMaths** activities set by the teacher, including one HotSheet. **Geography**: view the Inquisitive geography lesson. http://inq.co/class/spp Access code: 2561	**Mathematics:** <u>Recoding Frequency</u> Using the data collected from the - 'ROLL A DICE ACTIVITY', record the frequency for each number that was rolled in a table. See the Example of Frequency Table for 'ROLL A DICE ACTIVITY' below. **Science:** Go to Inquisitive and complete the interactive task https://www.inquisitive.com/interactive/1825-states-of-matter. After completing the interactive tasks, name the 3 states of matter and provide 2 examples for each state of matter. **Optional Extension**	**Mathematics:** <u>Displaying Results</u> Create a column graph to represent the frequency that each number was rolled from yesterday's ROLL A DICE lesson. Make sure you include a title for the graph. You also need to label the x and y axis. See the Example of a Column Graph for 'ROLL A DICE ACTIVITY' below. Complete the **HotMaths** activities set by the teacher, including one HotSheet. **Optional Extension Activity: French Test** The first four students to take a French test get an average of 4 marks.	**Mathematics:** Answer these multi-step word problems involving subtraction: - On a school trip 272 people visit a museum. There are 223 children and 16 teachers, the rest are parents. How many parents are there? - In a week Gemma saves $5.75, on Monday he has $2.55 on Wednesday his mum gives him 75cents. How much does he save the rest of the week? - At a recent clean-up of the playground. The 3 children collected 196 pieces of rubbish. Callum collects 64 pieces, Louise 73, so how many has Bonnie collected? - The teachers have 234 biscuits in the staff room. Miss Jordan eats 51, Miss Keddie eats 75, how many biscuits do	**Mathematics:** Complete the decimal subtraction questions. Remember to borrow if the number you are subtracting is larger than the number you are starting with. Have a go at the subtraction work problems. Make sure you are selecting ones that are challenging yet manageable. Complete the **HotMaths** activities set by the teacher, including one HotSheet. **Languages**: please complete any Languages work set by your Languages teacher on your

	Monday 26h July	Tuesday 27th July	Wednesday 28th July	Thursday 29th July	Friday 30th July
	Complete page 2 and 3 of this lesson. You can find these pages below. **Optional Extension Activity:** Collect the data in a spreadsheet in Microsoft Office 365- Generate a graph to represent the results. **Inquisitive Olympic Games** booklet Faster Higher,Stronger: https://www.inquisitive.com/12429/lesson/41-faster-higher-stronger	**Activity: Shifting Average** The average of four numbers is 48. If 8 is subtracted from each number, what is the average of the four new numbers? **Wellbeing**: Complete the Breathing Colours activity below. **Languages**: please complete any Languages work set by your Languages teacher on your Languages Teams account. **Viewing:** Watch this week's BTN episode and write a summary of one of the stories. https://www.abc.net.au/btn/	The next six students to take the same test get an average of 6 marks. What is the average for all 10 students? **Inquisitive Olympic Games** booklet Faster Higher,Stronger: https://www.inquisitive.com/12429/lesson/41-faster-higher-stronger **Wellbeing**: Complete the Shark Fin activity below.	the rest of the teachers eat? - Daniel has 523 comics he lends 246 to Cookie and 156 to James, how many does he have left? - Humara has $2.55. She buys a bag of chips for 52cents and a can of coke for $1. How much change does she get? Complete the **HotMaths** activities set by the teacher, including one HotSheet. **Optional Extension Activity: The Average Age** The sum of the ages of 5 teachers is 190. The mean age of the teachers is 10 years greater than the median age. The modal age is 5 years less than the median age. One of the teachers is 56 years old. How old are the other teachers?	Languages Teams account. **Optional Extension Activity: Growing Families** The table below shows some information about family sizes. Number of Children: 1, 2, 3, 4, 5 Number of Families: 6, 13, 9, 4, 1 Find: A) the mean number of children in a family B) the mean number of siblings that each child has.

© NSW Department of Education, Jul-21

	Monday 26h July	Tuesday 27th July	Wednesday 28th July	Thursday 29th July	Friday 30th July
Break	Break	Break	Break	Break	Break
After-noon	**P.E** Complete the P.E Workout by following along with 'The Body Coach's' YouTube clip. Make sure you have a towel and water bottle handy! https://www.youtube.com/watch?v=Og_f0_QO_Ko **Creative Arts:** Draw any regular 3D shape on some blank paper and try to add some shading to represent shadows. Refer to the next slide. You may use any type of pencils or crayons.	**P.E** Complete the P.E Workout by following along with the 'Cosmic Kids Yoga' YouTube clip. Make sure you have a water bottle and towel handy. https://www.youtube.com/watch?v=02E1468SdHg **Creative Arts**: Take photos or clearly recognisable 3D shapes around your home. Past them all on one page of a word document. Print out the sheet and cut them out. Paste the 3D images onto another paper to create an interesting collage.	**P.E** Complete the P.E Workout by following along with 'The Body Coach's' YouTube clip. Make sure you have a towel and water bottle handy! https://www.youtube.com/watch?v=f1DCBvypjNw **Dance:** Just Dance 2014 - Ghostbusters (Classic 5 Stars) PS4 - YouTube Click onto the link above or cut and paste it into your browser. Watch the dance moves and try to learn the dance routine. If you have your own 'Just Dance' video game, you can use that instead to learn a new dance routine.	**P.E** Complete the P.E Workout by following along with 'The Body Coach's' YouTube clip. Make sure you have a towel and water bottle handy! https://www.youtube.com/watch?v=f1DCBvypjNw **Dance:** Try and remember at least 5 dance moves from yesterday's lesson. Listen to some music that you like and see if you can use those dance moves and add some extra ones of your own. This could be a new dance routine to the music that you like. You may like to perform it in front of your family and have fun. See if they would like to join in as well.	**P.E** Complete the P.E Workout by following along with 'The Body Coach's' YouTube clip. Make sure you have a towel and water bottle handy! https://www.youtube.com/watch?v=gVN5Lg-q5zA **Activities:** Complete an activity from the "activities and ideas for home for parents of primary learners" sheet on the back page of this booklet. **Catch-up:** Finish any unfinished tasks from Monday – Thursday

EDUCATION WEEK

"Lifelong Learners"

Ed. week 26-30 July 2021

Task: Interview a parent or grandparent about this year's Education Week theme 'the importance of being a lifelong learner'.

Ask questions like these to understand what their education experience was like:

- what has changed in the world since they were your age in terms of learning
- throughout your life, what did you have to change or adapt for you to be successful in learning

Compare your experience of learning to your parent or grandparents and create an iMovie to showcase this comparison.

© NSW Department of Education, Jul-21

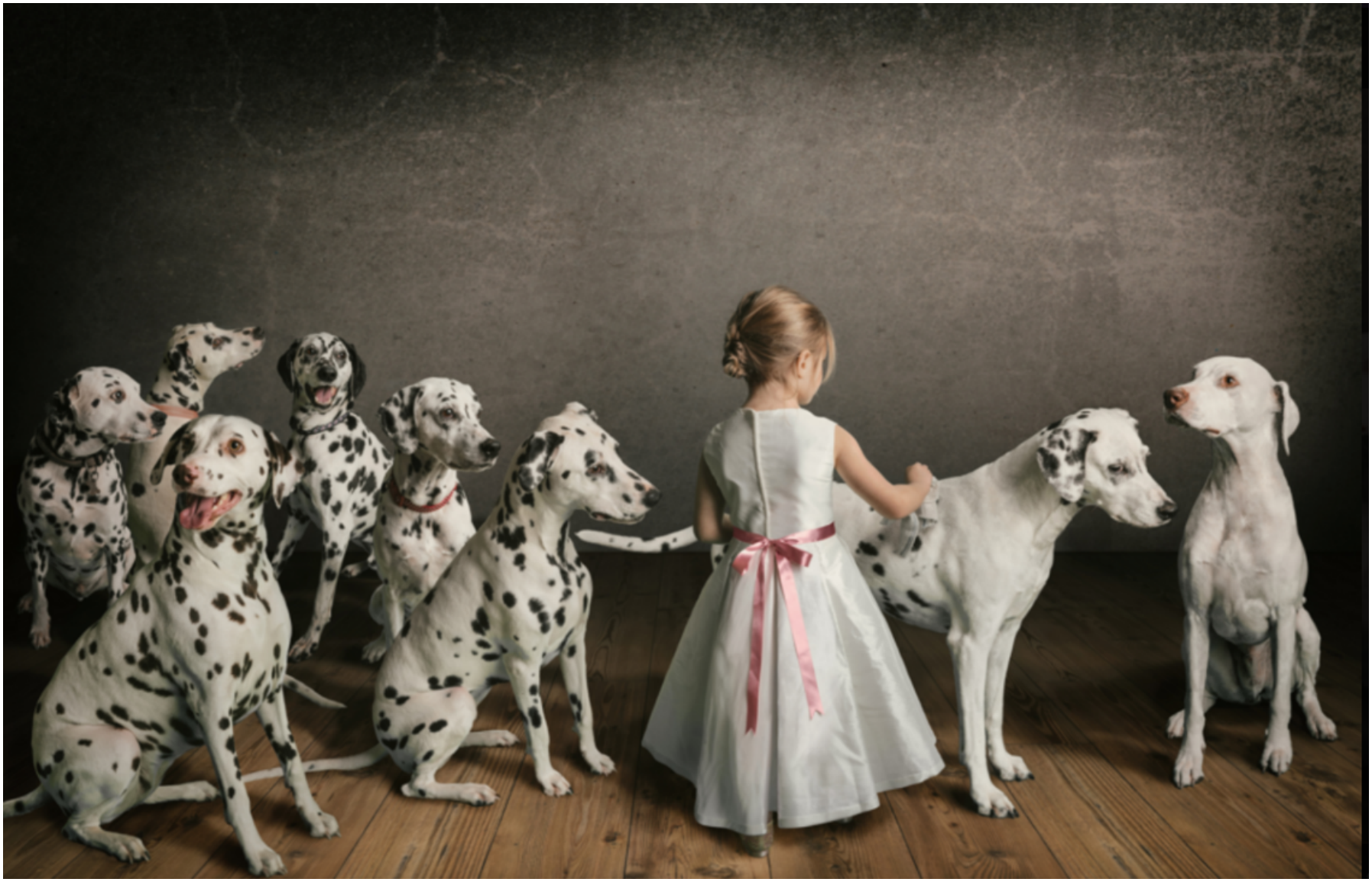

The Great Scam

© NSW Department of Education, Jul-21

Unit 21

ar a star glass

List Words
harsh
carpet
fasten
scarlet
regard
largely
discard
cardboard
palm
parcel
article
afterwards
department
guardian
argue
argument
draught
laughter
disaster
harbour
tomatoes
avocados
barbecue
paragraph
marvellous

Grapheme Chart

grapheme	word

1 **Colour** the graphemes that represent ★ ar a in the List Words.

2 **Go** to the List Words for Unit 21. **Count** the sounds and identify all the graphemes in each List Word.

3 **Write** any other letters that can represent ★ ar a on the Grapheme Chart. **Write** one word example for each.

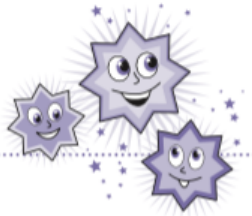

4 **Colour** words where you hear ★ ar a in each column.

ar charge dollar carried farther swarm
a graph medal hasten wander ghastly
al calm although halves bald palm
ar guard quarter quarrel guarantee guarded
au daughter sausage draughts laughter aunt

5 **Write** List Words according to the following graphemes to fit the lines.

We had a _ar_____ _ar_____ under a _al_ tree. There was a lot of _au_____ until our _uar____s started to ar___. It turned into a ___a____. The ar_____ was _ar____ about a _ar_____ _ar___ floating on the _ar____. It was full of bright __ar___ ___a____ and rich green ____a___.

6 **Decode** these singular words. **Write** the plural forms of the words in the correct columns below.
★ **Code clue**: trac = cart. Go to Helpful Hint 23.

ssalc	flac	peehs	otamot	ytrap	namow
thguard	frahw	hcrats	ytnua	yatas	flah
htoot	odacova	srossics	nomlas	dlihc	ymra

Add s	Add es	Change y to i and add es	Change f or fe to ve and add s	No change	Word change

 ISBN 978 1 74135 160 6

7

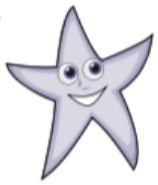

Read the dictionary entry for the word *barbecue* and answer the questions below.

Go to Activity 10 page 25.

bar bargain

barbecue (say **bah**-buh-kyoo) noun

1. a fireplace or metal frame for cooking over an outdoor fire
2. a meal cooked over an outdoor fire
3. a party outdoors where barbecued food is served

Word use: other spelling *barbeque*, *bar-b-q*
Word History: from Spanish *barbacoa*, from Haitian *barbokg*

1. Write the two guide words at the top of the page in this dictionary to help you find the word **barbecue**. _____ _____
2. The letters in brackets beside the headword tell you how to _____ the headword.
3. Write the letters this dictionary has used to represent (ar a) _____, (er ar or a e i o u) _____ and (k c q ck x kw ch) _____ in **barbecue**?
4. The word part in bold type in brackets beside the headword is the word part you emphasise when you say the headword. Write the word part that is emphasised when you say **barbecue**. _____
5. What part of speech is the headword? _____
6. How else can the headword be spelled? _____, _____
7. From which languages did this word originate? _____ _____
8. Show which of the above meanings for **barbecue** has been used in each sentence by writing 1, 2 or 3 beside them.
   - We built a barbecue in our back yard. ___ • Our family has a barbecue every Saturday night. ___
   - Mum has invited our friends over for a barbecue to celebrate my birthday. ___
9. What page number in your own dictionary has the code that explains how to pronounce words? ___

8 **Circle** the best meaning for the first word in each group. **Use** your dictionary to help.

harsh: rough, swamp, startling	**regard**: laugh, consider, march	**discard**: garbage, passed, dispose
draught: breeze, plan, animal	**afterwards**: sooner, later, latter	**disaster**: storm, problem, calamity
paragraph: story, article, part	**guardian**: carer, person, doctor	**department**: section, market, garage

Challenge

These groups of letters are in alphabetical order. **Write** the missing letters on the first line.
Unjumble these letters to write List Words next to them.

_ b _ d _ f g h i j k l m n o _ q _ s _
_____ _____

_ b c d _ f _ _ i j k _ m n o p q _ s _ _
_____ _____

_ b c d _ _ g h i j k l m _ o p q r _ _
_____ _____

_ b _ d _ f g h i j k _ m n o p q _ _ _
_____ _____

_ b _ d _ f g h _ j k _ m n o p q _ s _
_____ _____

_ b _ d _ f g h i j k _ m n o _ q _
_____ _____

_ b c d _ f _ h i j k l _ _ o p q _ s _ _
_____ _____

_ b c _ e f _ _ i j k l m n o p q _ s _ _
_____ _____

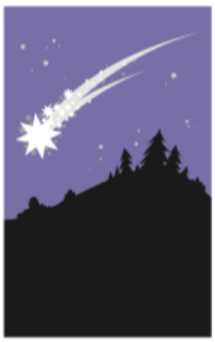

ISBN 978 1 74135 160 6

Framework for teaching (non-digital) – Stage 3 sample

© NSW Department of Education, Jul-21

SLW20

ar a

harsh

carpet

fasten

scarlet

regard

largely

discard

cardboard

palm

parcel

article

afterwards

department

guardian

argue

argument

draught

laughter

disaster

harbour

tomatoes

avocados

barbecue

paragraph

marvellous

ISBN 978 1 74135 153 8

SXW20

oa o_e ow o

appropriate													
chauffeur													
cocoa													
composer													
echoes													
hotelier													
localise													
loneliness													
megaphone													
microscope													
momentary													
monotone													
motionless													
motorised													
oceanic													
pneumonia													
poetic													
postponed													
quotation													
supposedly													

Word Work Grid

Complete each of the activities in this grid. Write the date you completed each activity on the line provided.

Syllable Sort Write your spelling words in order from the least amount of syllables to the most. Words with the same number of syllables should be in alphabetical order. Date:_____	**Odd One Out** For each of your spelling words, write four words. One is your spelling word, two relate to your spelling word and one is the odd word out that doesn't fit with the other two. Date:_____	**Wacky Words** On a sheet of paper, write your spelling words in different directions, filling up the whole sheet. Use different colours and types of writing for each word. Date:_____	**Word Detective** Write three clues about each of your spelling words. Ask someone to try to guess your spelling words using your clues. Date:_____	**Digging in the Dictionary** Use a dictionary to find the definition and write a sentence for each of your spelling words. Date:_____
Rhyming Wheels Think of as many words as you can that rhyme with your spelling words. Date:_____	**Alliteration** Write a sentence for each of your spelling words using as much alliteration as possible. Date:_____	**Sentence Smart** Write a sentence for each of your spelling words. Date:_____	**Story Time** Write a story using as many of your spelling words as you can. Underline each of your spelling words. Date:_____	**Sort Them Out** Sort the words on your spelling list into three different categories of your choice. Date:_____
Word Search Create your own word search using all the words on your spelling list. Date:_____	**Handwriting Hero** Write out your spelling words in your very best cursive hand writing. Date:_____	**Letter Lingo** Write a letter to a friend. Use as many spelling words in your letter as you can. Date:_____	**Words Within Words** Make a list of as many smaller words as you can find from your spelling list. Date:_____	**Code Breaker** Use the code guide to make a code for each of your spelling words. Date:_____

TeachStarter.com

© NSW Department of Education, Jul-21

Map of the World Lesson

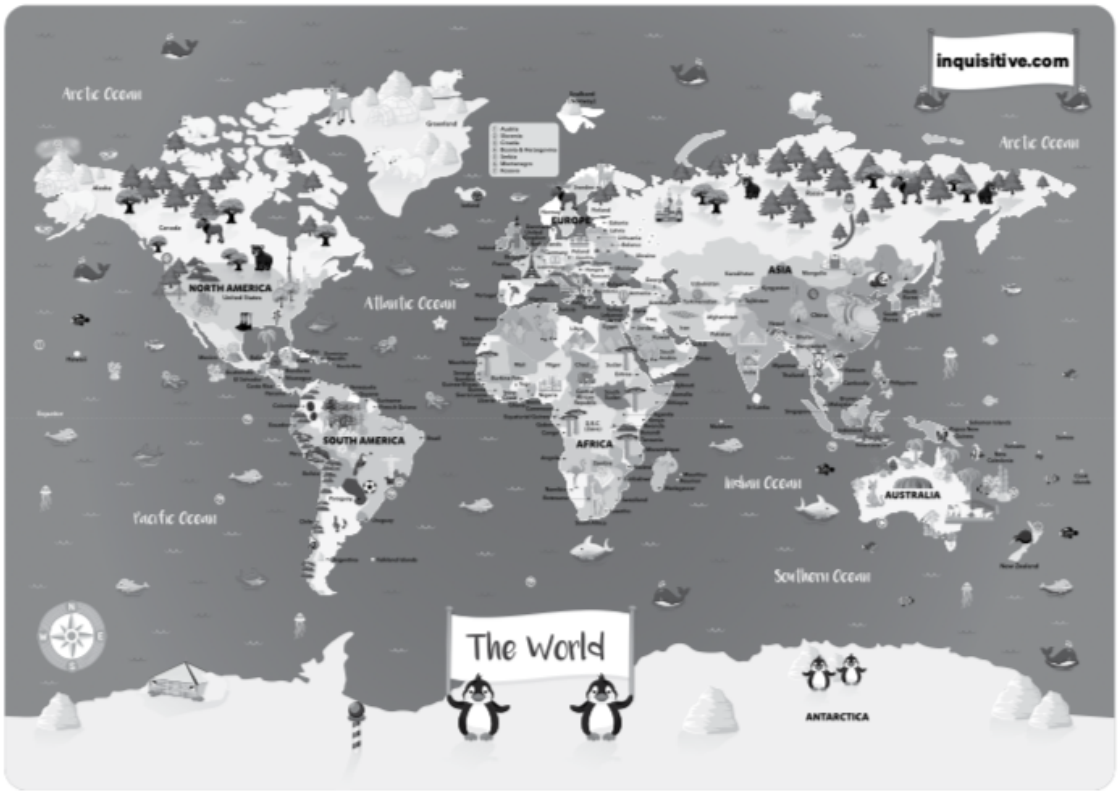

1 Find and list each of the five oceans of the world.

1. _____ 2. _____ 3. _____

4. _____ 5. _____

2 Find and list each of the seven continents of the world.

1. _____ 2. _____ 3. _____

4. _____ 5. _____ 6. _____

7. _____

3 What is the largest country in the world? _____

4 Are there more countries in the Northern Hemisphere or the Southern Hemisphere?

_____

5 Name three countries in Asia that start with S.

1. _____ 2. _____ 3. _____

6 Which country is located closest to Australia? _____

© Inquisitive Pty Ltd.

© NSW Department of Education, Jul-21

7 These are the seven natural wonders of the world:

- ☐ Northern Lights (Aurora Borealis)
- ☐ Grand Canyon
- ☐ Mount Everest
- ☐ Victoria Falls
- ☐ Harbor of Rio de Janeiro
- ☐ Great Barrier Reef
- ☐ Paricutin Volcano

Find and circle each one on the map by looking for this symbol: ⓦ
Tick them off as you find them.

8 In your own opinion, categorise each of the seven natural wonders using the categories below. Some may belong in more than one category.

Natural beauty	Overall size and scale

Needs protecting	Unusual and unique

Create two of your own categories:

How does the Olympic Games affect people locally, regionally and globally?

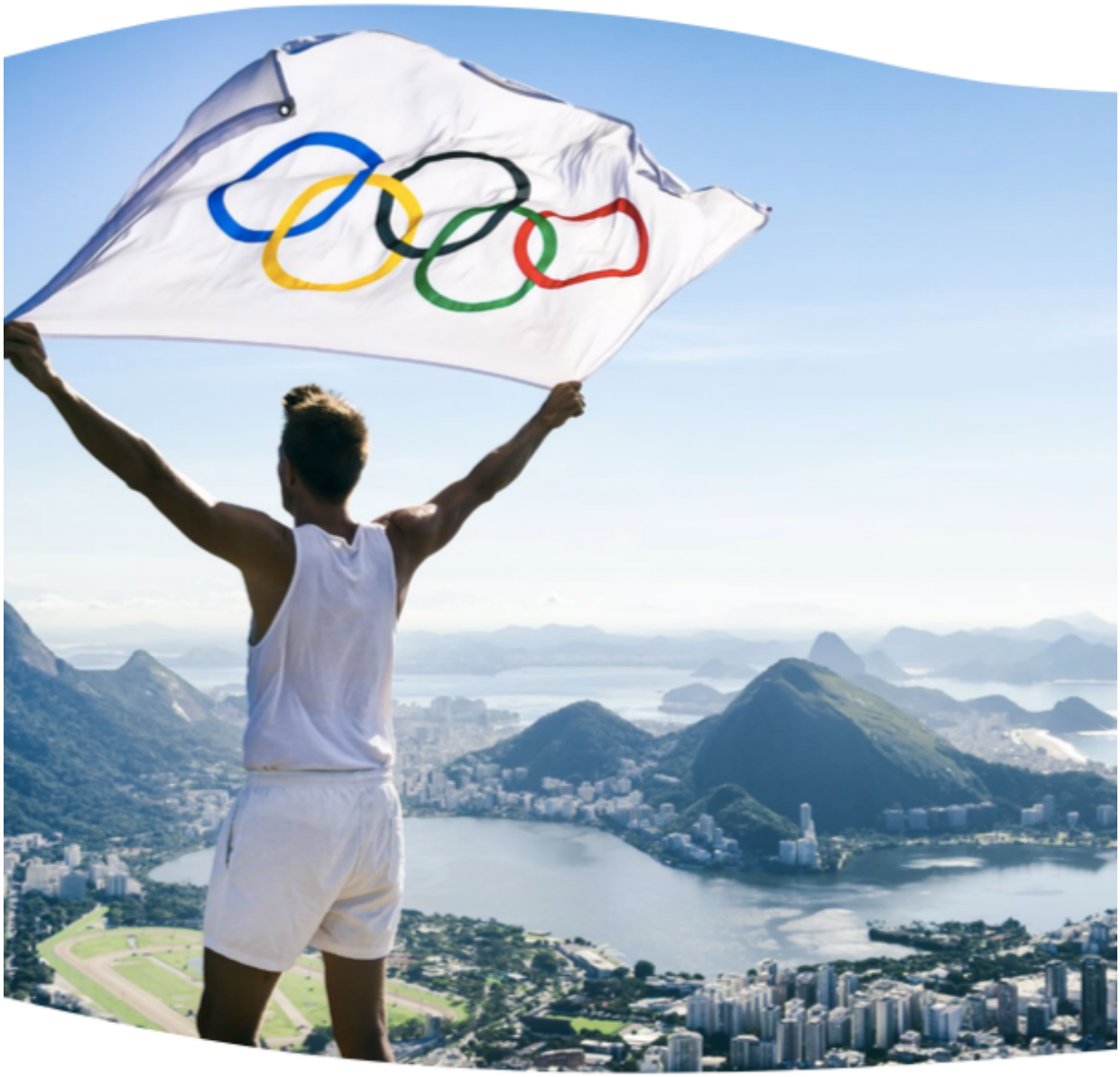

How does the Olympic Games affect people locally, regionally and globally?

1. Watch the video about the Olympic Games.
2. Watch the video again and as you are watching, jot down things that you find interesting, important, or meaningful, then circle or highlight the three things that stand out most for you.

3.

Colour	Symbol	Image

a For one of the things you've listed, choose a **colour** that you feel best represents or captures the essence of that idea.

b For another one, choose a **symbol** that you feel best represents or captures the essence of that idea.

c For the other one, choose an **image** that you feel best represents or captures the essence of that idea.

4. Find out what the core values of the Olympics are. How does this video support these values?

5. Watch the video about the Sydney Olympic Games.
6.

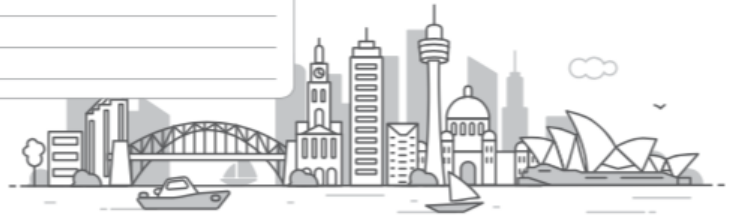

How do you think the hosting of the games was going to affect the following groups of people:

Government and Games committee officials	The citizens of Sydney

The citizens of other parts of Australia	Australian athletes

The Australian building industry

© NSW Department of Education, Jul-21

7 Hosting the Olympics in Sydney had many effects on the city and the nation. Categorise the effects in the table below.

- 47 000 people volunteered
- A record number of tickets were sold
- Cathy Freeman carried the Aboriginal and Australian flags in her lap of honour
- Gold Banksia award given for efforts in frog conservation
- Olympic arts festival held

Cultural	Social	Economic

Environmental	Indigenous

8

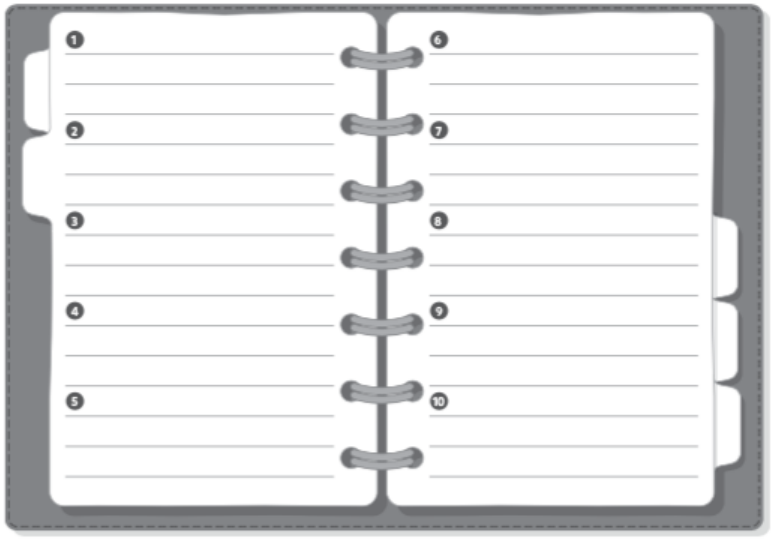

Greenpeace gave the Sydney Olympics a "fair" report. Make a list of all the negative impacts you think hosting the Olympics could have on people and the environment of a city. Add some negative impact points for the world in general as well.

9

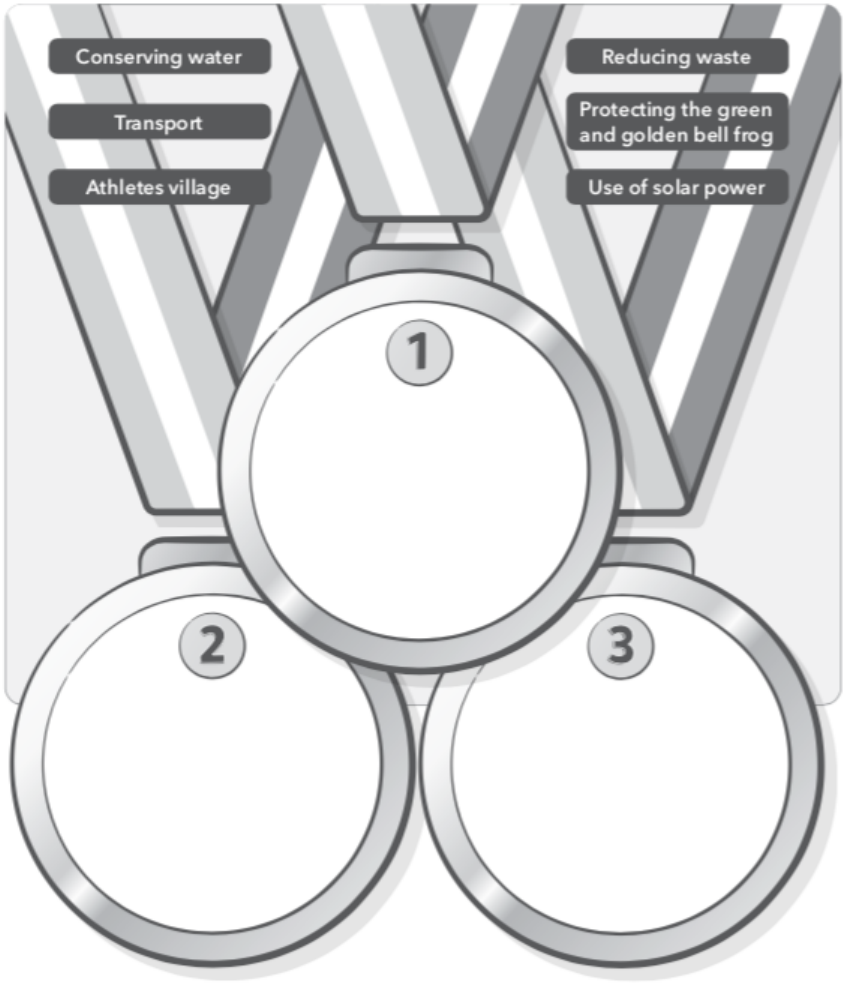

The Sydney Olympics was awarded the honour of being the first green games. Use the information from the website provided to find out some key details about three of the green initiatives listed below.

10

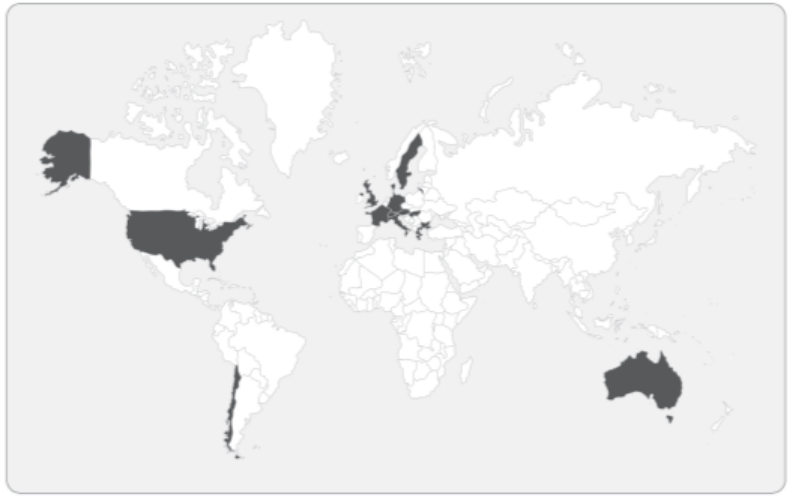

The countries in black on the map below were the ones to compete in the first modern Olympic Games in 1896. Using arrows where necessary, label each of the competing countries and add a title to the map.

11 Find three interesting facts about the 1896 Games and list what effects they would have had.

Facts		Effects
	→	
	→	
	→	

12 There have been many controversial Olympic moments over the years. Choose one of the ones listed below and conduct your own research into what happened.

- Ben Johnson. 1988.
- Tonya Harding and Nancy Kerrigan. 1994.
- South Africa. 1964–1988.
- USA and Russia. 1980 and 1984.
- Stephen Bradbury. 2002.

One sentence explaining what happened:

_____

_____

_____

_____

Plus	Minus	Interesting

Possible effects:

Local	Regional	Global

© NSW Department of Education, Jul-21

13 How might hosting the Olympics affect where you live? Create your own Olympic Games bid for your town or city for 2032 with a video, or power point presentation.

Possible effects	Ideas for my bid

 © Inquisitive Pty Ltd.

BREATHING COLOURS

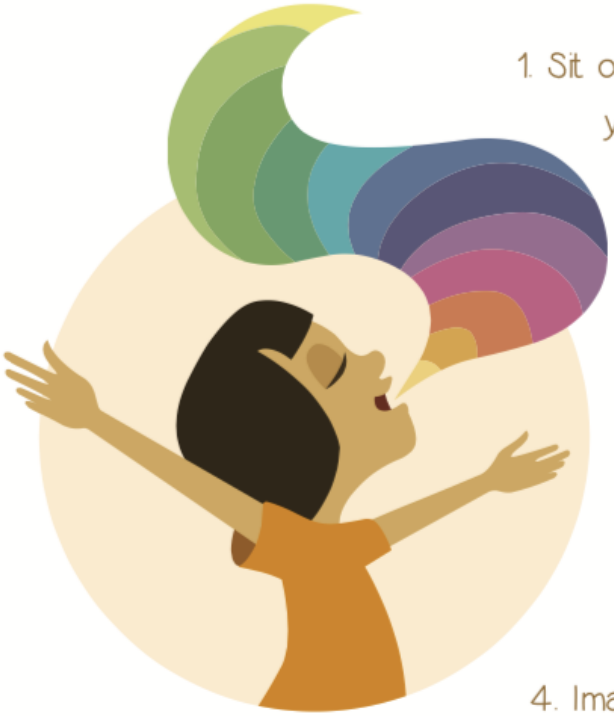

1. Sit or stand comfortably. Keep your body straight. Be still and silent. Soften your breath and shut your eyes.
2. Think of a relaxing colour. It can be any colour, as long as it reminds you of relaxing.
3. Now think of a colour that represents stress, sadness or anger.
4. Imagine you are surrounded by the relaxing colour. No longer is the air clear; it is the relaxing colour.
5. Take a deep breath in and imagine breathing in the relaxing colour. Imagine the colour filling your lungs.
6. As you breathe out, imagine that your breath is the colour of stress.
7. See the stress colour mix into the relaxing colour around you. Watch it disappear.
8. Breath in your relaxing colour. Breath out your stress colour.
9. Continue for 3 to 5 minutes or until the teacher says, "Stop".

© NSW Department of Education, Jul-21

SHARK FIN

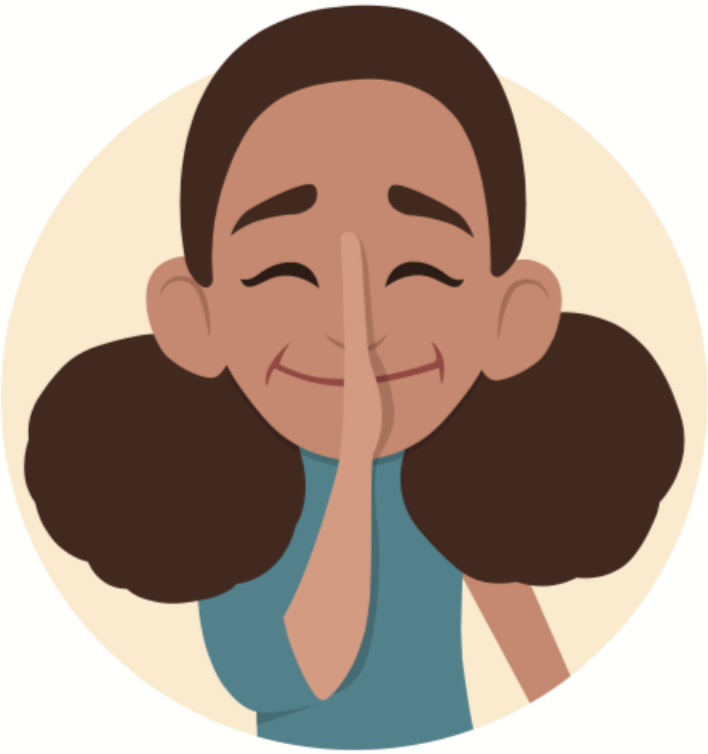

1. Sit or stand comfortably. Keep your body straight. Be still and silent. Soften your breath and shut your eyes.
2. Place the side of your hand on your forehead, with your palm facing out to the side.
3. Slide your hand down your face, in front of your nose.
4. Say "Shhh" as you slide your hand down your face.
5. Complete this once, or repeat 2 to 3 times.

© NSW Department of Education, Jul-21

OLYMPIC HOST CITY

Inquiry Research Task

Every four years, the modern Olympic games are held in a selected host city. People from around the world attend the major sporting event as an athlete or spectator. Athletes train hard to be selected and participate in a range of sporting events. They compete to break personal and world records and to win a gold, silver or bronze medal.

Major international cities nominate themselves to go into the running to be selected as the next host city. Being the host city of the Olympics has its advantages and disadvantages.

Task:

- **Research the history of the Olympic host cities and the selection process.**
- **Identify the advantages and disadvantages to having the Olympics in your city.**
- **Use your findings to write a speech.**
- **Present your speech to your classmates.**

To complete the first part of this task (researching), you will need to apply an inquiry approach of gathering information. This involves:

- developing questions to research about the advantages and disadvantages of a city hosting the Olympics
- collecting information from a range of primary and secondary sources
- recording it in dot-point form, using the graphic organiser provided
- evaluating the usefulness of the information you have collected, and selecting which information will be included in your speech
- communicating your findings by drafting, rehearsing and presenting your speech.

To complete the second part of this task (presenting), you will need to have an understanding of how speeches are structured. This includes:

- **Introduction** – introduce the selection process for an Olympic host city
- **Description** – describe the advantages and disadvantages of a city hosting the Olympics
- **Conclusion** – summarise the impact of being an Olympic host city.

A planning sheet has been provided to help you draft your speech.

TeachStarter.com

Name _____ **Date** _____

Olympic Host City – Speech Planning Sheet

Introduction: (Introduce the selection process for an Olympic host city)

Description: (Describe the advantages and disadvantages of a city hosting the Olympics)

Conclusion: (Summarise the impact of being an Olympic host city)

TeachStarter.com

© NSW Department of Education, Jul-21

Name _____ Date _____

Research Graphic Organiser

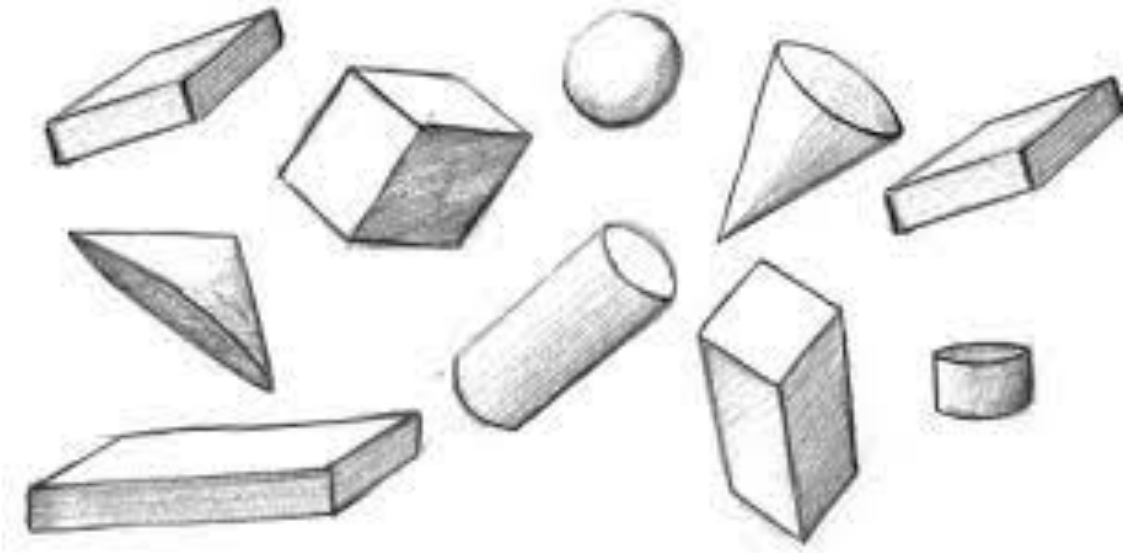

Advantages to Hosting the Olympics	Disadvantages to Hosting the Olympics

Example of Frequency Table for ‘ROLL A DICE ACTIVITY’

Frequency Table

	1	2	3	4	5	6
Number of times rolled.						

Frequency Table as a Percentage, Decimal and Fraction.

	1	2	3	4	5	6
Fraction						
Decimal						
Percentage						

© NSW Department of Education, Jul-21

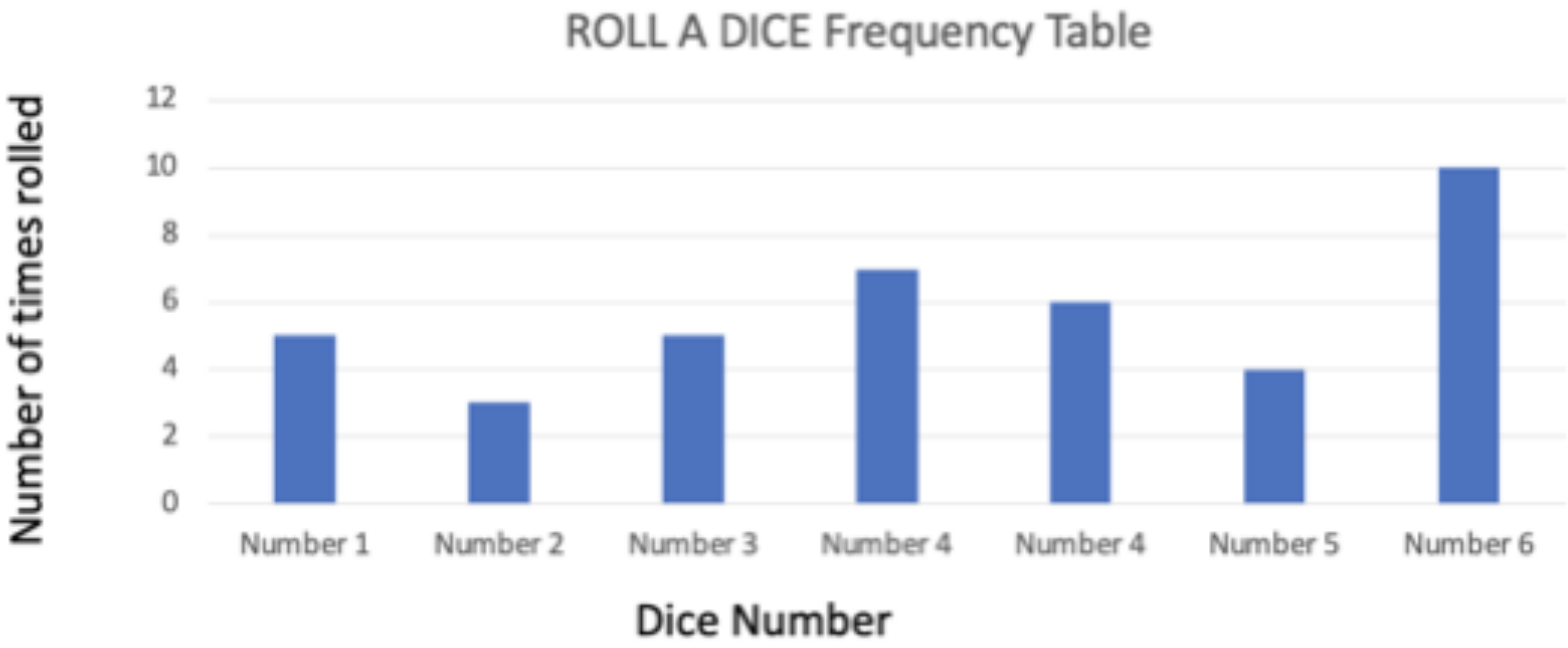

Example of Column Graph for ‘ROLL A DICE ACTIVITY’

Subtracting Decimals

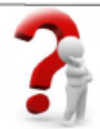

1)	2)	3)	4)	5)
0.8	0.9	1.3	6.8	9.7
- 0.3	- 0.4	- 0.3	- 3.4	- 5.5

6)	7)	8)	9)	10)
1.2	4.5	7.3	9.2	6.7
- 0.6	- 2.6	- 3.9	- 2.4	- 5.9

11)	12)	13)	14)	15)
16.3	22.2	56.7	95.9	115.5
- 10.6	- 1.4	- 28.3	- 59.4	- 5.6

Word Problems

16) Miss Ramsden weighs her suitcase ready for her holidays. It weighs 7.6kg. She takes out shoes that weigh 2.3kg. How heavy is her suitcase now?	17) I collected 45.2ml of rain on Sunday. 3.4ml of water evaporated overnight. How much rain was left in the bucket on Monday?
18) Joe had $30.50. He spent $15.30 at the shop. How much money does Joe have left?	19) Jill weighed 63.9kg after Christmas. She exercised and lost 4.2kg. How much does she weigh now?

© NSW Department of Education, Jul-21

Subtraction word problems - Start with two questions from the middle. If you feel they are too easy answer the questions on the right. If they are too hard, answer the questions on the left.

1A. 3453 children go to Holly Brook School. 1947 go to Red Lane School. What is the difference in the two totals?	1B. I sell my house for $85,144. I owe the bank $32,375. How much money do I have left to spend on a new house?	1C. I sell my house for $424,512. I owe the bank $236,678. How much do I left to put towards buying a new house?
2A.I have $5215 saved up to go on holiday. I spend $2340 on the hotel. How much do I have left to spend on flights?	2B. In a year, Anne earns $32,317. Her husband earns $28,698. How much more does Anne earn than her husband?	2C. A factory produces 343,354 loaves of bread on a week day. On a Saturday, it produces 156,759. How many loaves are produced on a week day?
3A. I need to collect 4,106 stamps to complete my collection. I have 1,893. How many more so I need to collect?	3B. A factory produces 64,523 bars of chocolate per week day. On a Saturday, it produces 48,549 bars. How many more bars are produced on a week day?	3C. A warehouse packages 602,635 pizzas in a week. On Friday, 236,797 pizzas are loaded into trucks to sell in the supermarkets. How many are left at the warehouse?
4A. Len has $8164. He spends $1926. How much does he have left?	4B. A farm has 71,431 chickens. It sells 52,485 to the farm up the road. How many are left?	4C. 833,128 people watched The X Factor on Saturday night. After 10 minutes, 548,199 people had changed the channel. How many people were left watching The X Factor?
5A. A journey is 7,342 kilometres in total. I have already travelled 3,587. How many kilometres are left to travel?	5B.A city has a population of 93,150 people. 34,593 of these are over 60 years old. How many are below 60?	5C. A store has takings of $639,827 in January. In February, it makes $275,984. How much more does the store make in January than February?
6A. 6,530 people live in Red Town. 1,745 of them have a dog. How many people do not have a dog in Red Town?	6B. During the year, 32,786 fiction books are bought from a shop and 18,259 non-fiction books are bought. How many more fiction books are bought?	6C. The population of Longport is 726 540. The population of Bridgeford is 559 856. How many more people live in Longport than Bridgeford?
7A. North Yorkshire has an area of 8309km². South Yorkshire's area is 1560km². How much larger is North Yorkshire?	7B. A warehouse has 63,170 sacks of potatoes in stock. 29,485 are dispatched. How many are left in the warehouse?	7C. A family has a budget of $2500 for the total cost of a holiday. They spend $1198.79 on flights and $750 on accommodation, how much will they have left for spending money?