Framework for Learning from Home – Year 2 T3 W10 13th – 17th Sept

You will need help from a parent/carer. Show each completed activity to your parents so they can check it and/or help you post it on Seesaw. Remember to have regular breaks throughout the day for crunch and sip, recess and lunch, stretching and moving throughout the house in between activities. Please remember to take care with your work and present it neatly.

	Monday 13/9	Tuesday 14/9	Wednesday 15/9	Thursday 16/9	Friday 17/9
Morning Literacy	**Spelling-** We are looking at Soundwaves- Unit 28. The sounds this week are 'y' and 'u' as in yoo, e.g., yoyo and computer. Use the template provided (or draw your own), and write as many 'y' and 'u'(yoo) words as you can think of. 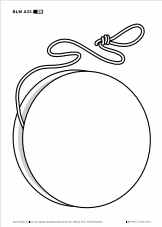 Visit the website for access to the sound, chants and games this week. www.soundwaveskids.com.au *Access code*: puff231 **Reading:** Visit https://in2era.com.au/home Username: hurstville Password: hurstville Choose a **picture book or a book at your level** and read for enjoyment. Try to aim for	**Reading:** Visit https://in2era.com.au/home Username: hurstville Password: hurstville Choose a **picture book or a book at your level** and read for enjoyment. Try to aim for 10-20 minutes of reading. **Independent Writing Task** **Independently** write a persuasive text to answer: **Are bugs the perfect pet?** 1. Use high modality for your statement of opinion. 2. Use sequence sentence openers for your arguments. 3. Use a conclusion sentence opener for your conclusion.	**Spelling – Segmenting Sounds** Find the segmenting tool on the soundwaves website and work out how many sounds each word has and which letters match. www.soundwaveskids.com.au *Access code*: puff231 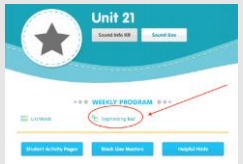 **Reading & Writing** Read 'Willy and Hugh' by Anthony Brown. Look at the picture of Willy walking through the park. What do you think Willy is thinking? Write a sentence in the thought bubble to show what he is thinking and feeling.	**Spelling - Textbook** We have uploaded the first page of Unit 28 from the Soundwaves textbook. Complete the activities. Do the first page ONLY. 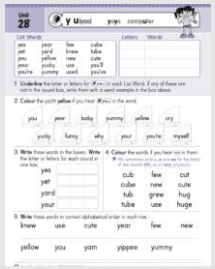 **Reading & Writing** Read 'Willy and Hugh' by Anthony Brown. In the story, the new friends Willy and Hugh went to the Zoo and the Library. Choose another location where they might go and create your	**Spelling - Textbook** We have uploaded the second page of Unit 28 from the Soundwaves textbook. Complete the activities. Do the second page ONLY 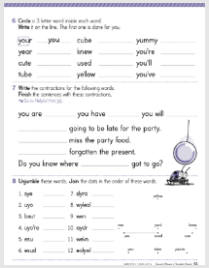 Explore some sounds and play the games for this unit on the Soundwaves website. www.soundwaveskids.com.au. *Access code*: puff231

10-20 minutes of reading.

Persuasive Writing

Re-view the book 'The Perfect Pet' by Margie Palatini https://www.youtube.com/watch?v=eWa63fkck8g

Re-read your topic sentences with examples from yesterday.

Under the title 'Sequencing Topic Sentences', use this table of sentence openers for each of your arguments.

1.Strong Argument	Firstly, First, First of all, In the first place, One reason is, To begin with,
2. Weak Argument	Secondly, Next, Also, Furthermore, Moreover, In addition, A further point,
3.Strongest Argument	Thirdly, Finally, Lastly,

For example:

***First**, a bug isn't too loud so you can keep it as a secret pet.*

***Next**, a bug doesn't scratch so you can safely carry it in your pocket.*

Title	***Are bugs the perfect pet?***
Introduction/ Statement of Opinion	
Argument 1	
Argument 2	
Argument 3	
Conclusion	

Upload your writing to SeeSaw.

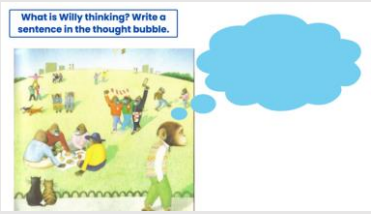

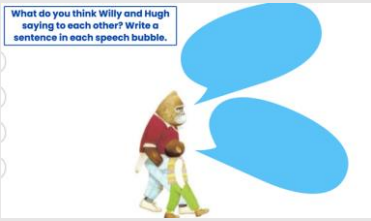

Look at the picture of Willy and Hugh. What do you think they might be saying to each other. Write a sentence for Willy and a sentence for Hugh in the speech bubbles.

own additional page to add to the book. For example. They might go to the beach, the movies, the acquarium or a location of your choice.

Draw a picture of Willy and Hugh at the location and write a sentence or two about what they are doing.

Reading- Visit https://in2era.com.au/home

Username: hurstville
Password: hurstville

Choose a **picture book or a book at your level** and read for enjoyment. Try to aim for 10-20 minutes of reading.

© NSW Department of Education, Aug 21

	***Finally**, a bug isn't too big so you can take it everywhere with you.* Upload your writing to SeeSaw.				
Break	Break	Break	Break	Break	Break
Middle Maths	**Maths – Patterns and Algebra** Sometimes, we need to calculate the missing number in a number sentence. This means we need to use our knowledge of addition and subtraction to help us find our answer. For example: 35 - __ = 10 Your job is to find the missing number in each subtraction number sentence. Complete the activity uploaded to Seesaw. **iMaths-** Go to the games section and choose a game to play. www.imaths.com.au *Access code*: tent495	**Maths – Patterns and Algebra** Your job is to find the missing number in each subtraction number sentence. Complete the activity uploaded to Seesaw. **iMaths-** Go to the games section and choose a game to play. www.imaths.com.au *Access code*: tent495	**Maths – Patterns and Algebra** Create three different subtraction number sentences with a missing number. For example: 40 - __ = 30 27 - __ = 10 35 - __ = 15 Please remember to look at the examples to help you. **Wellbeing Wednesday** *Create a beautiful spring artwork. Spring has sprung! Which means flowers are blooming, birds are singing butterflies are flapping and bees are buzzing. Draw, paint, collage, or create a spring artwork. Look at the examples attached for ideas. There is lots of colour in spring so be sure to make your artwork	**Maths – Volume** Click on the video in Seesaw to watch the lesson on volume. Volume is the amount of space occupied or enclosed by a solid shape 1. a) Circle the object with the largest volume. b) Order the objects in volume order from smallest to largest. 2. Draw the volume level on each of the bottles. 3. Find 4 objects around your house/classroom and take a photo of each. Order them from largest volume to smallest volume. **iMaths-** Go to the games section and choose a game to play. www.imaths.com.au *Access code*: tent495	**Maths – Volume** Click on the video to watch the lesson on volume. Volume is the amount of space occupied or enclosed by a solid shape. Today you are looking at the volume of different shapes by counting how many cubes that shape is made up of. 1. Calculate each shapes volume by counting how many cubes were used to construct it. Write your answer next to the number of cubes. 2. Challenge page! Calculate each shapes volume by counting how many cubes were used to construct it. Write your answer under the shapes. Remember- not all cubes are shown! **iMaths-** Go to the games section and choose a game to play. www.imaths.com.au *Access code*: tent495

			lovely and bright. 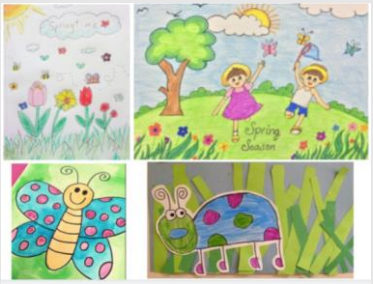		
Break	Break	Break	Break	Break	Break
Afternoon	**Join your library zoom with Miss Wadley <u>if you can!</u>** The details of these zooms are in your seesaw class. **<u>Community Language</u>** Please complete today's activity from your community language teacher.	**<u>Geography –</u>** Listen to Ms Wadley read the next section of 'Are We There Yet?' Grace's family go to Sydney, our home. They do some exciting things like go to Sydney Harbour and watch the fireworks over the Sydney Harbour Bridge. List some of your favourite places to go in Sydney, or your favourite things to do in Sydney. Draw some pictures next to your words.	**<u>Wellbeing Wednesday</u>** *Go for a walk with a family member. *Make a paper aeroplane and see how far you can fly it. Ideas can be found at this link: <u>https://www.youtube.com/watch?v=54noZe-0B1c</u>	**<u>Science: Earth and Space</u>** **<u>Reduce, Reuse, Recycle</u>** Watch the video on recycling (on Seesaw) explaining why it is important to recycle and then complete the two activities. These are uploaded on Seesaw for you to complete.	**<u>PDHPE</u>** This is our 8th week of Got Game. Watch the video below for some Home Sport Skills on Cricket and Rugby League with Ben. <u>https://www.loom.com/share/cba37524cfaf48539cb64358f980a82b</u>

© NSW Department of Education, Aug 21

Week 10 Unit 28 Spelling Words				
yes	year	few	cube	**Sight Words**
yet	yard	knew	tube	read
you	yellow	new	cute	thirteen
your	yucky	use	you'll	were
you're	yummy	used	you've	fourteen
				Sunday

BLM A33

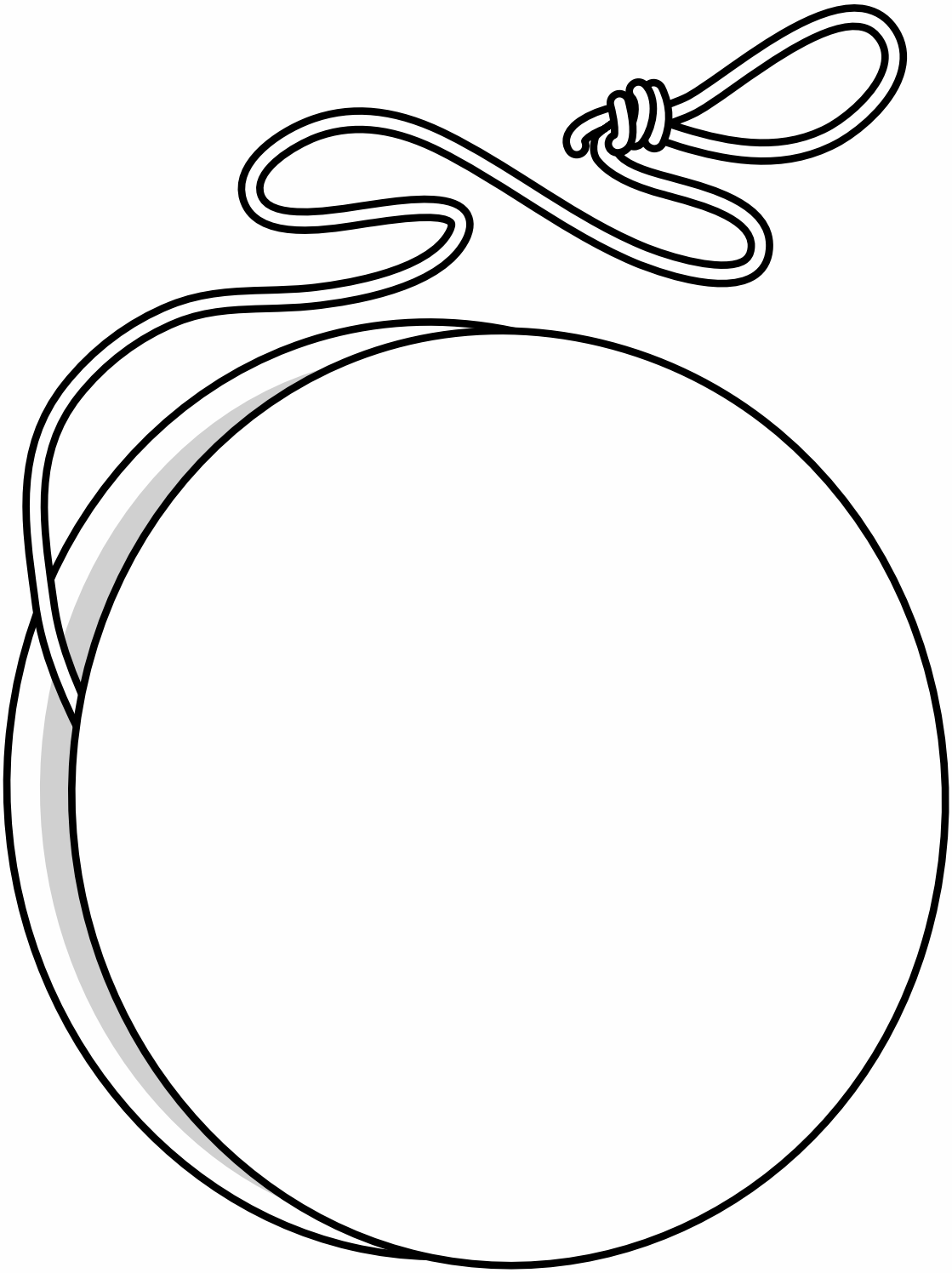

ISBN 978 1 74135 150 7

© NSW Department of Education, Aug 21

Unit 28

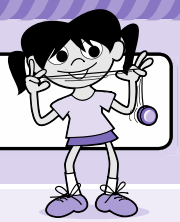

y u(yoo) **yoyo** **computer**

List Words

yes	year	few	cube
yet	yard	knew	tube
you	yellow	new	cute
your	yucky	use	you'll
you're	yummy	used	you've

Letters	Words

1 **Underline** the letter or letters for y u(yoo) in each List Word. If any of these are not in the sound box, write them with a word example in the box above.

2 **Colour** the yacht **yellow** if you hear y u(yoo) in the word.

you year baby yummy yellow cry

yucky funny why your you're myself

3 **Write** these words in the boxes. **Write** the letter or letters for each sound in one box.

yes			
yet			
yard			
your			

4 **Colour** the words if you hear yoo in them.

★ We sometimes write **u_e** and **ew** for the blend of two sounds yoo, as in cube /c/y/oo/b/.

cub	few	cut
cube	new	cute
tub	grew	hug
tube	use	huge

5 **Write** these words in correct alphabetical order in each row.

knew use cute year few new

_____

yellow you yam yippee yummy

_____

 ISBN 978 1 74135 157 6

6 **Circle** a 3 letter word inside each word.
Write it on the line. The first one is done for you.

your	you	cube	_____	yummy	_____
year	_____	knew	_____	you're	_____
cute	_____	used	_____	you'll	_____
tube	_____	yellow	_____	you've	_____

7

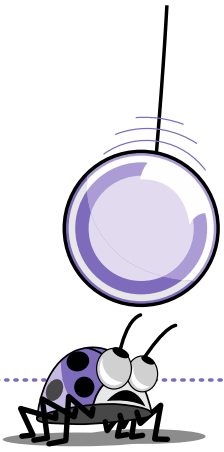

Write the contractions for the following words.
Finish the sentences with these contractions.
Go to Helpful Hint 13.

you are _____ you have _____ you will _____

_____ going to be late for the party.

_____ miss the party food.

_____ forgotten the present.

Do you know where _____ got to go?

8

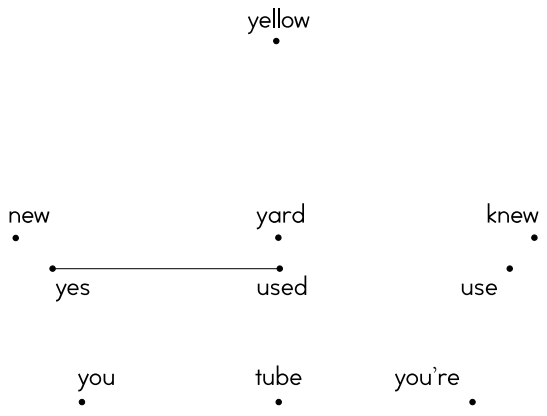

Unjumble these words. **Join** the dots in the order of these words.

1. sye _____
2. uyo _____
3. beut _____
4. uyo're _____
5. esu _____
6. esud _____
7. dyra _____
8. wyleol _____
9. wen _____
10. aydr _____
11. wekn _____
12. eolywl _____

© NSW Department of Education, Aug 21

Volume

Volume is the amount of space occupied or enclosed by a solid shape.

1.

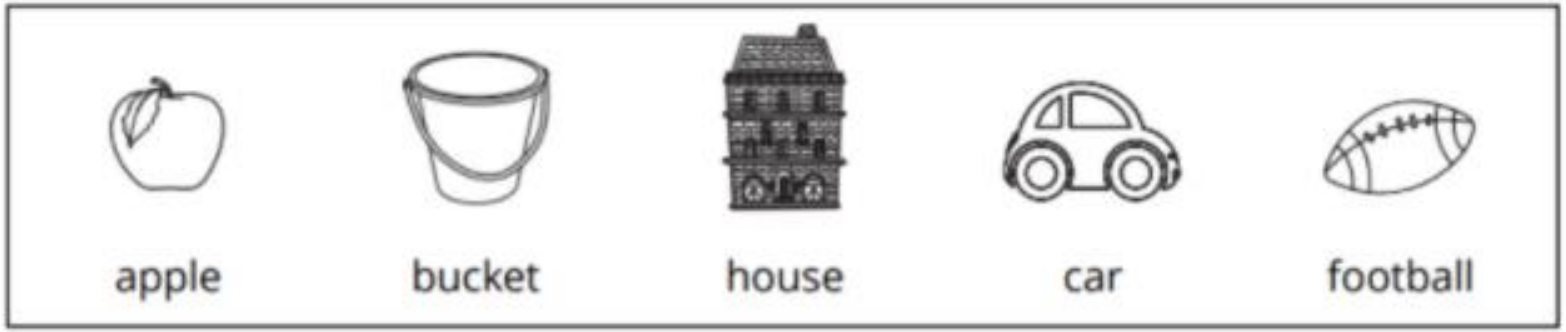

Circle the object below with the largest volume.

2.

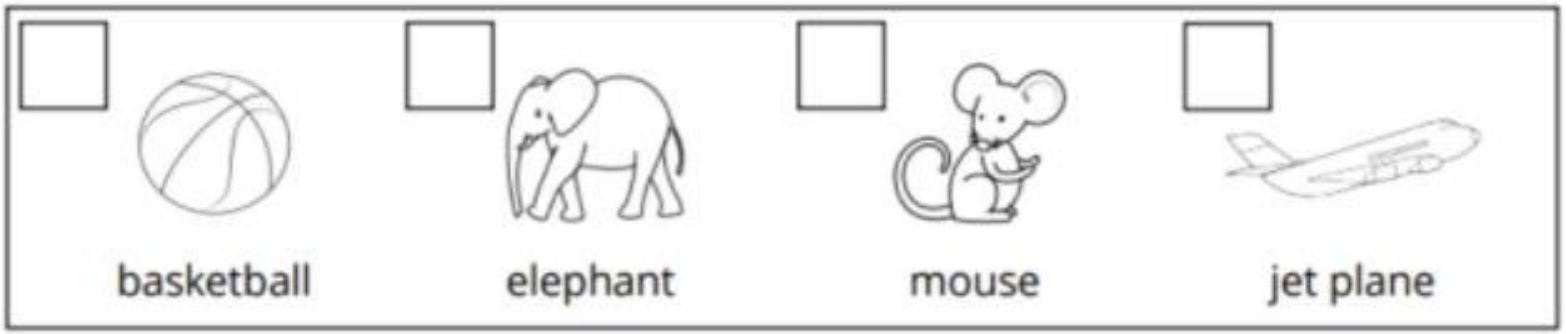

Number the objects below in ascending order. Write a 1 beside the object with the smallest volume, through to a 4 for the largest volume.

Can you draw a line on each container to show the water level at the correct volume?

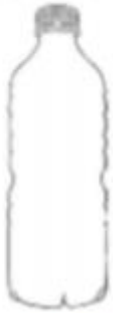

half full

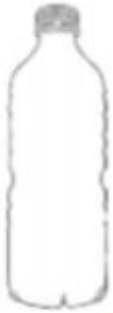

nearly full

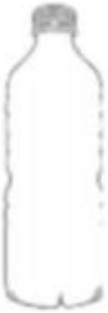

nearly empty

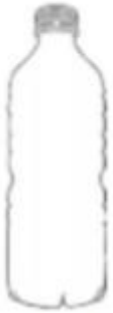

full

© NSW Department of Education, Aug 21

Volume Lesson 2

Calculate each shapes volume by counting how many cubes were used to construct it. Write your answer next to the number of cubes

1 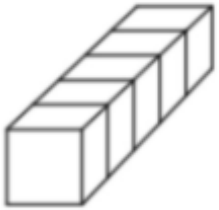 Number of cubes:	2 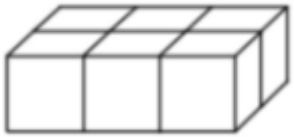 Number of cubes:	3 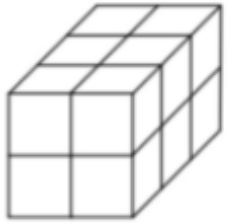 Number of cubes:
4 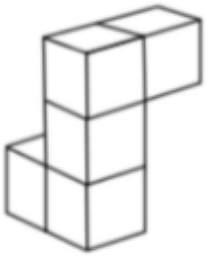 Number of cubes:	5 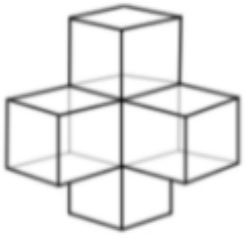 Number of cubes:	6 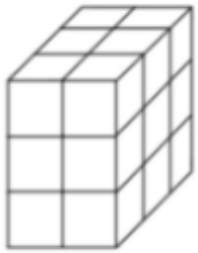 Number of cubes:

CHALLENGE:
Calculate each shapes volume by counting how many cubes were used to construct it. Write your answer under the shapes.

HINT: not all cubes are shown

1.

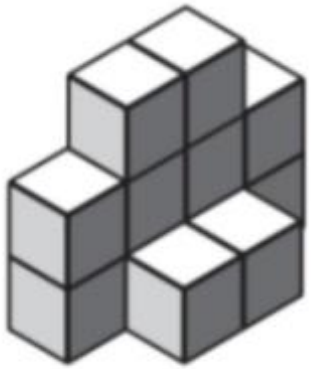

2.

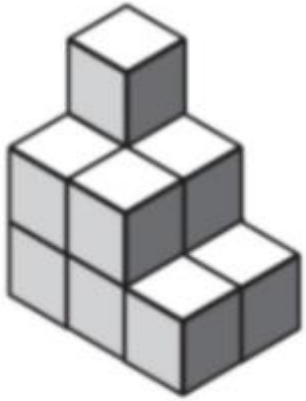

3.

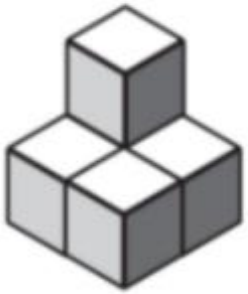

© NSW Department of Education, Aug 21